How many?

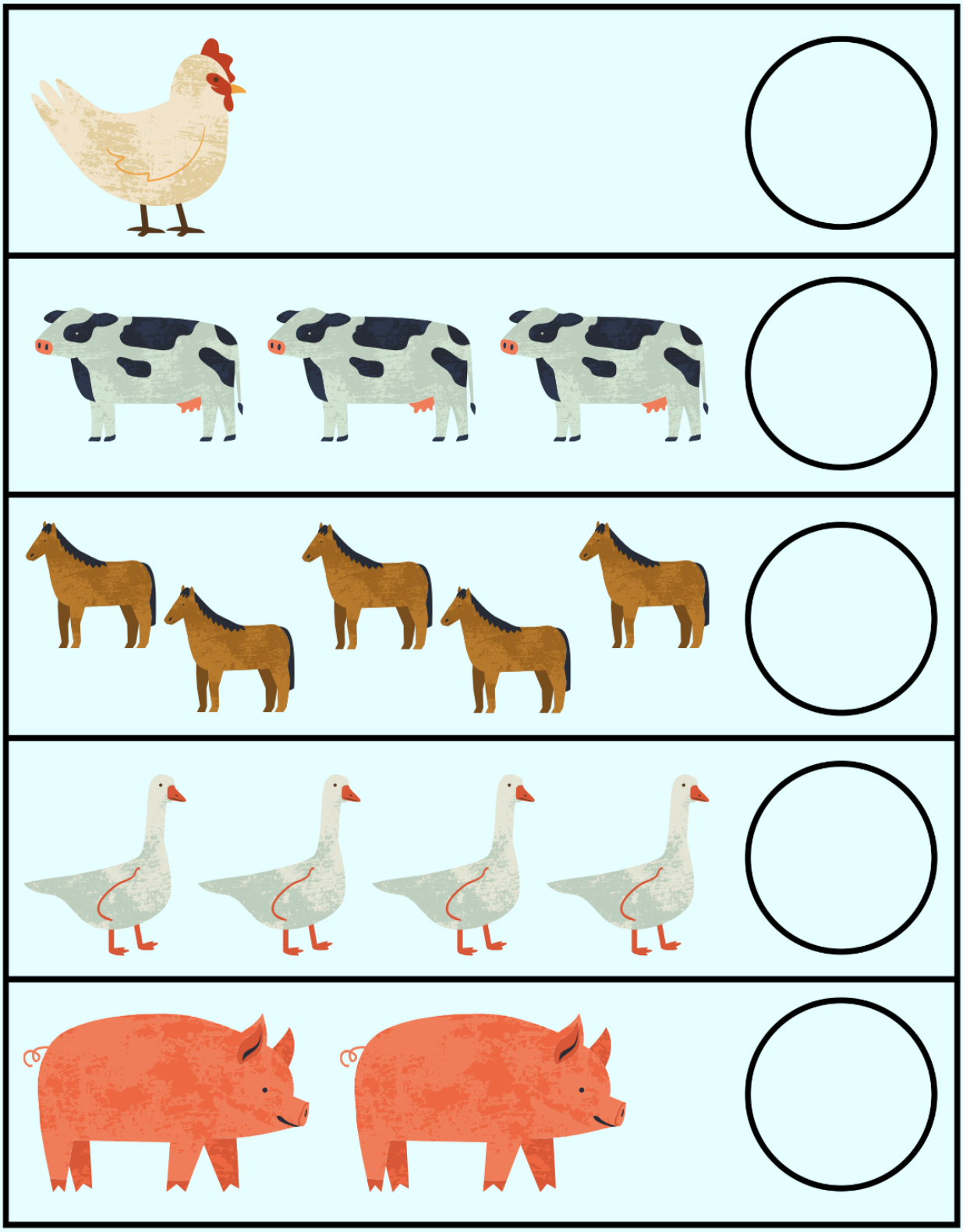

Count the farm animals and write the numbers (1-5) in the boxes.

Copyright © smarteducation.au

How many?

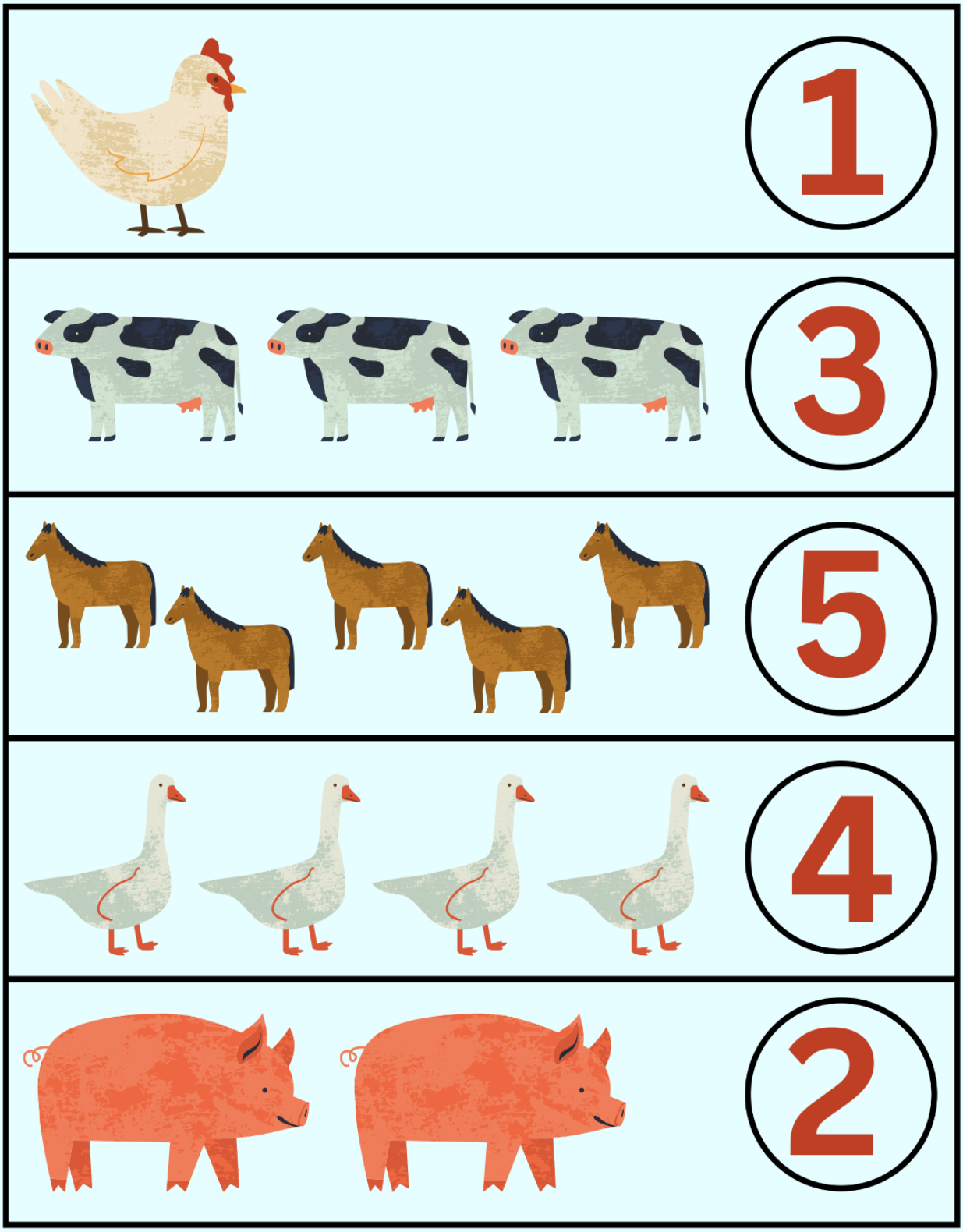

Count the farm animals and write the numbers (1-5) in the boxes.

Copyright © smarteducation.au