LET'S COUNT SHAPES!

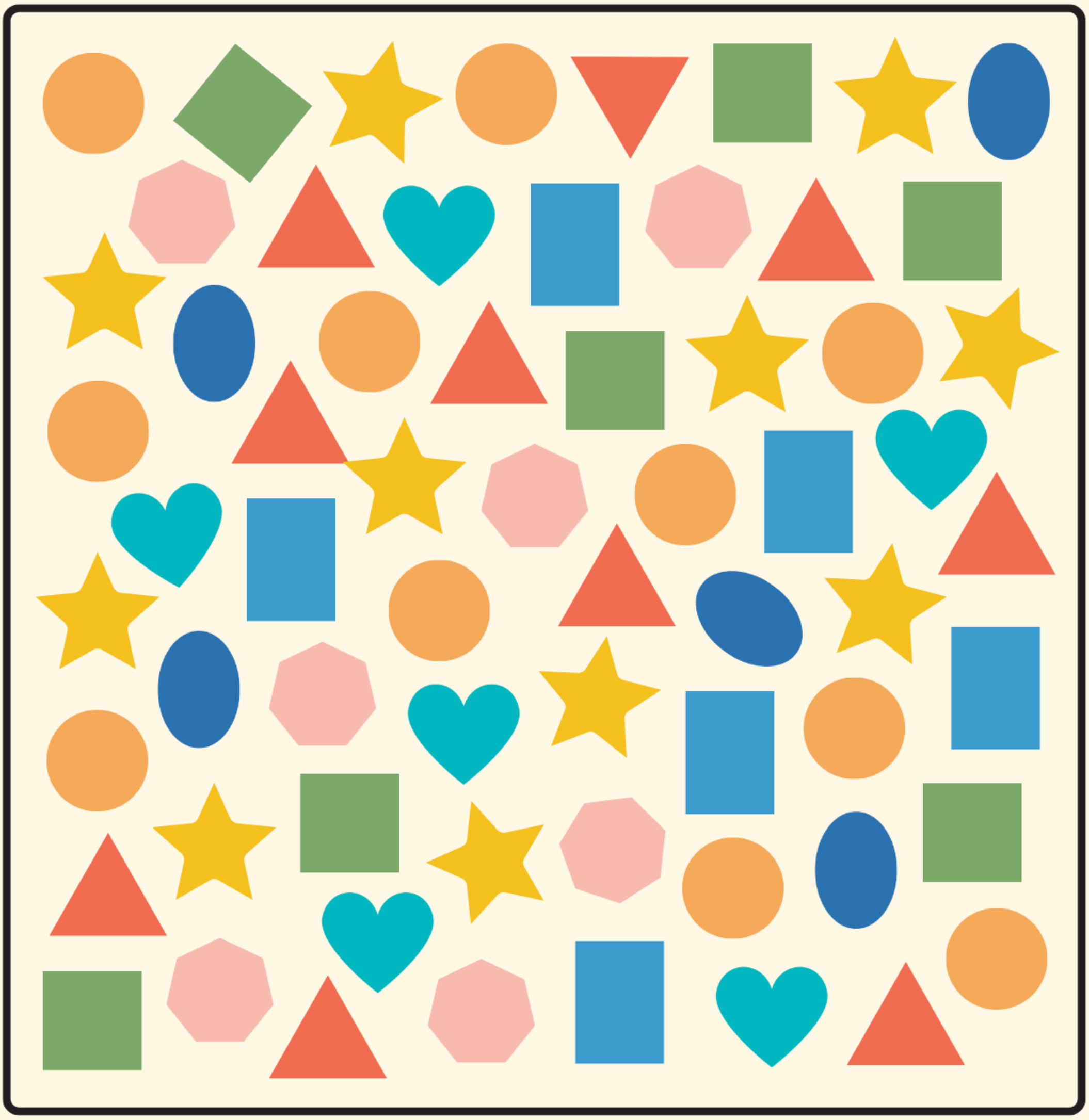

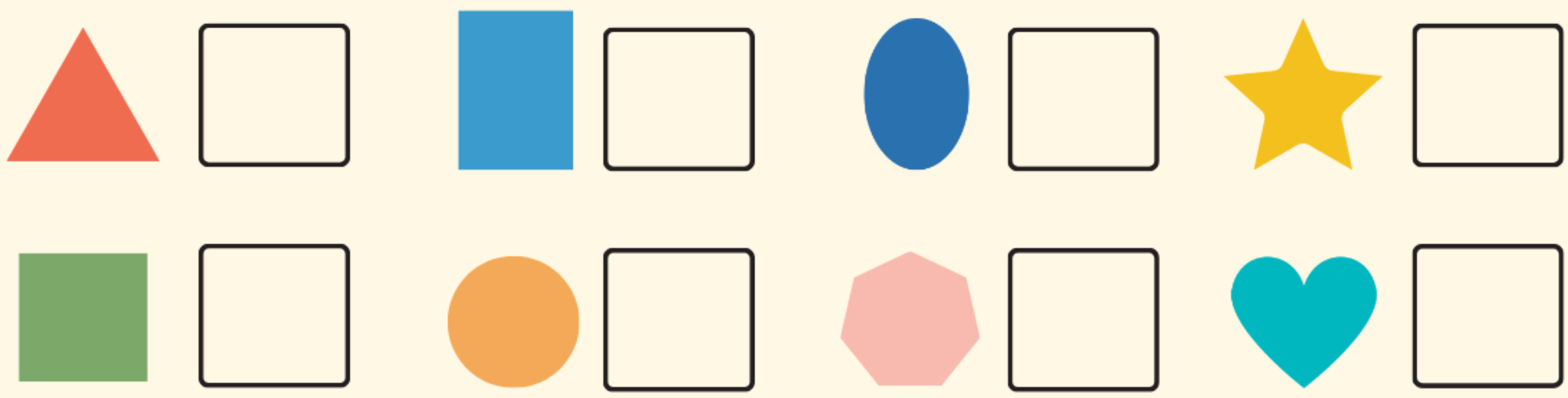

How many shapes are there? Count and write.

Copyright © smarteducation.au