SUBTRACTION

Subtract and write the correct answer in the box.

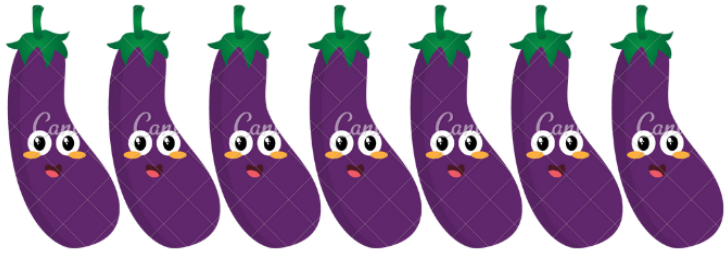	7-4 =
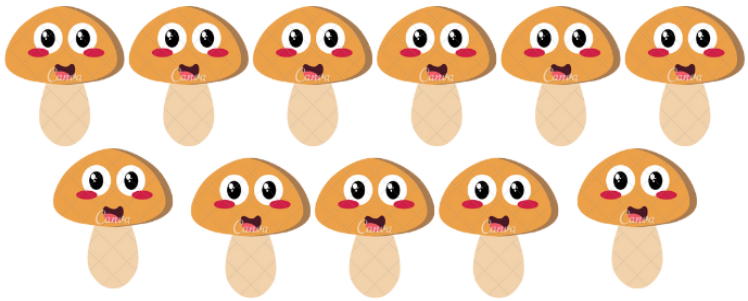	11-5 =
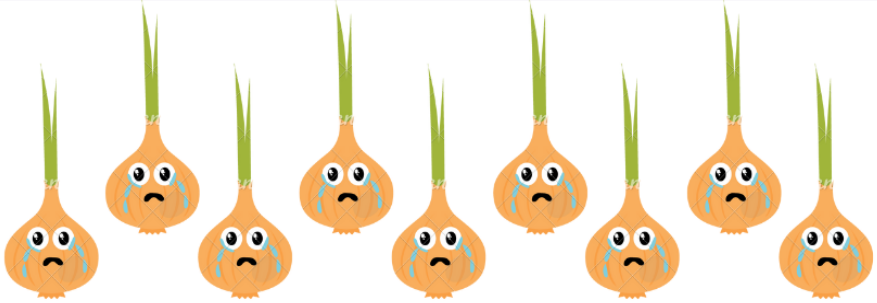	9-6 =
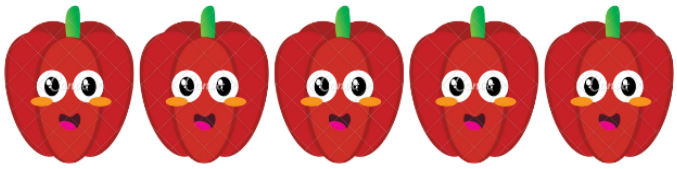	5-2 =
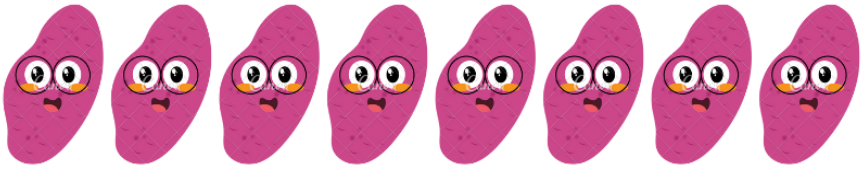	8-6 =

Copyright © smarteducation.au

SUBTRACTION

Subtract and write the correct answer in the box.

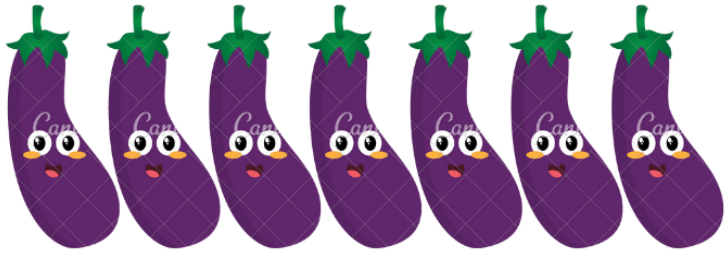	7-4 = 3
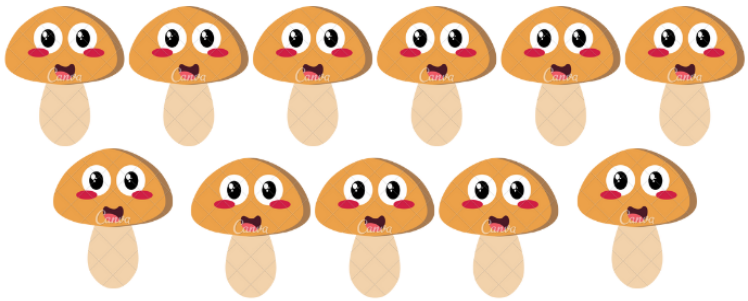	11-5 = 6
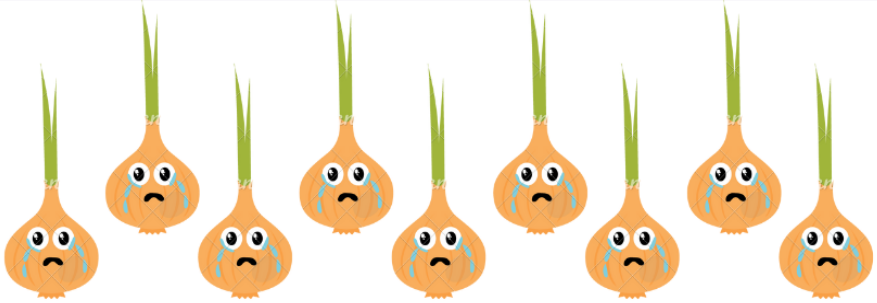	9-3 = 6
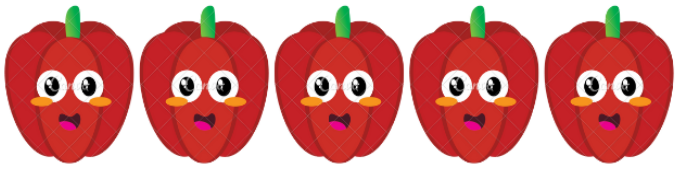	5-2 = 3
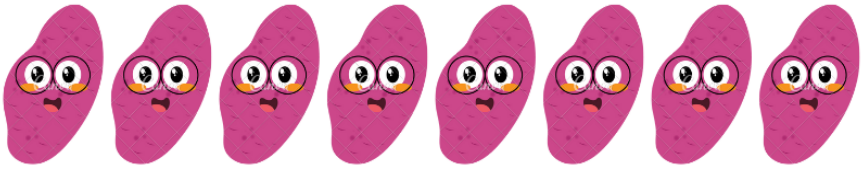	8-6 = 2

Copyright © smarteducation.au