SUBTRACTION

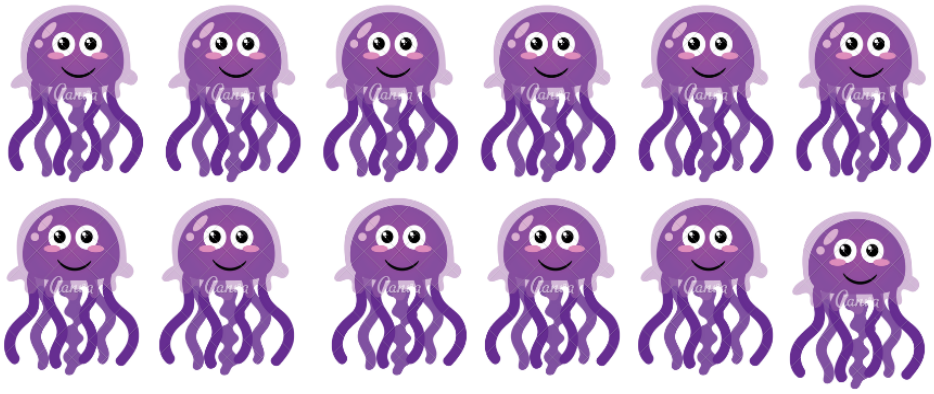

Subtract and write the correct answer in the box.

12-6 =

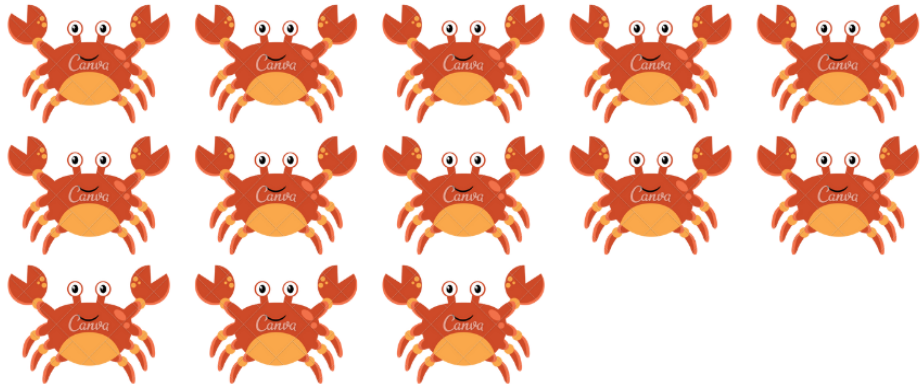

13-6 =

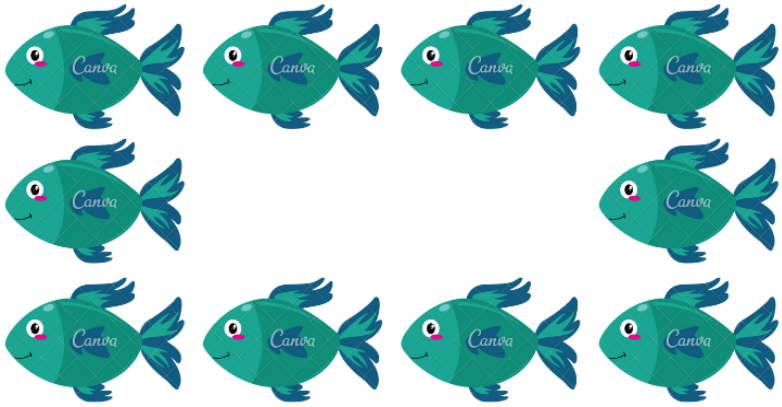

10-6 =

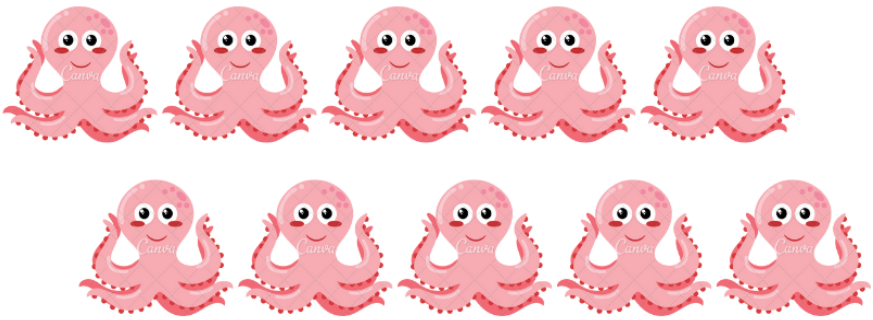

10-4 =

Copyright © smarteducation.au

SUBTRACTION

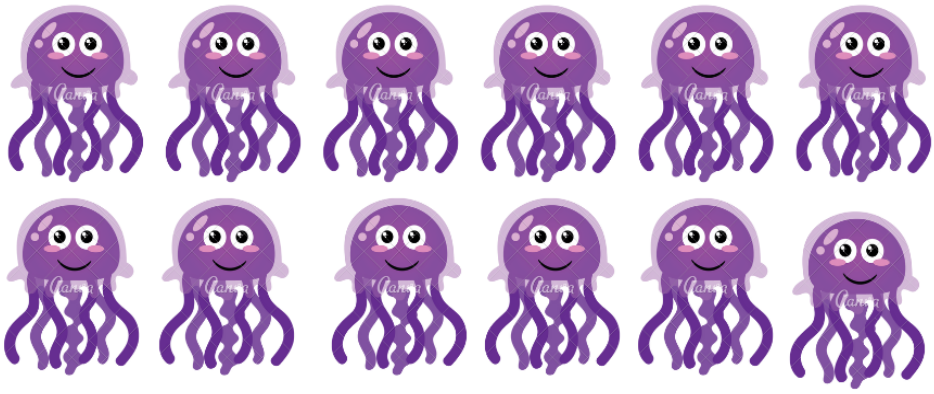

Subtract and write the correct answer in the box.

12-6 = 6

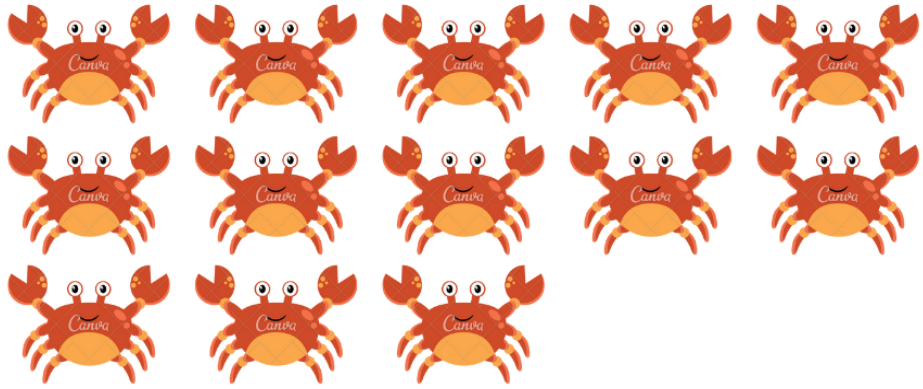

13-6 = 7

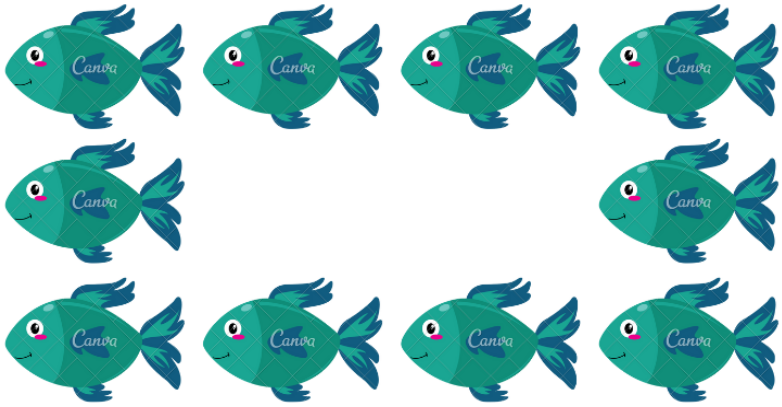

10-6 = 4

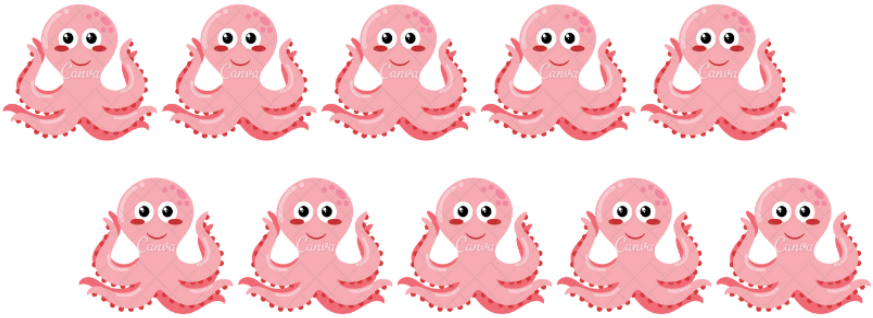

10-4 = 6

Copyright © smarteducation.au