SUBTRACTION

Subtract and write the correct answer in the box.

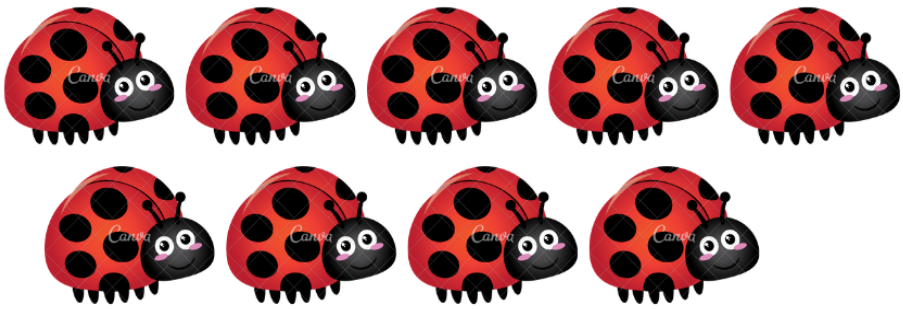

9-3 =

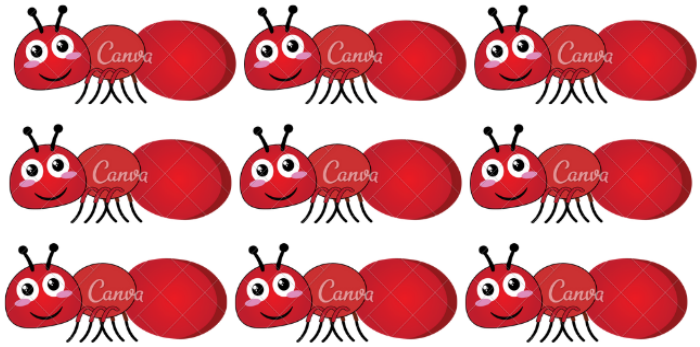

9-6 =

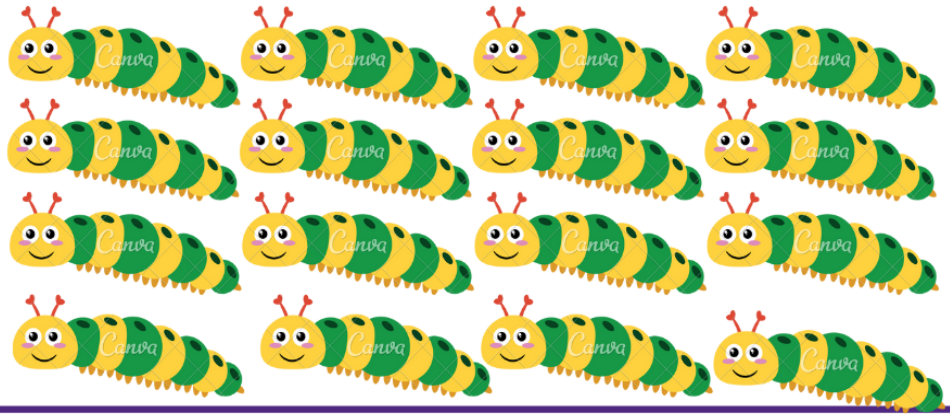

16-4 =

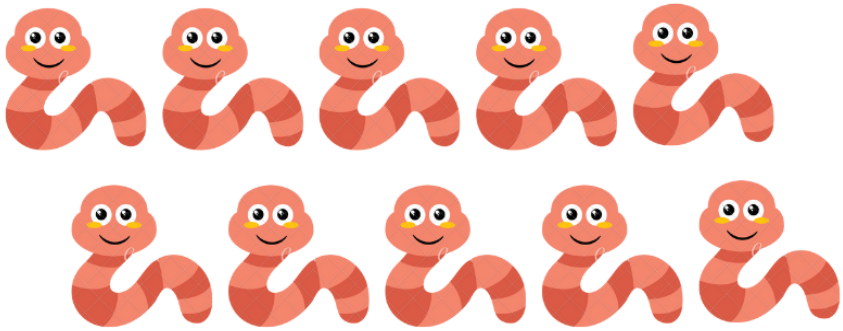

10-6 =

Copyright © smarteducation.au

SUBTRACTION

Subtract and write the correct answer in the box.

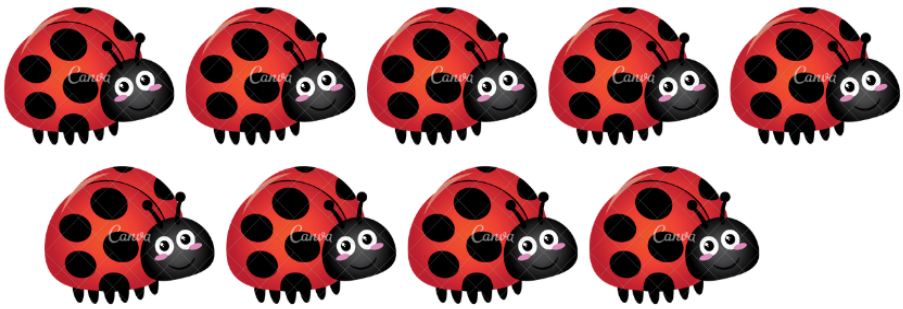

9-3 = 6

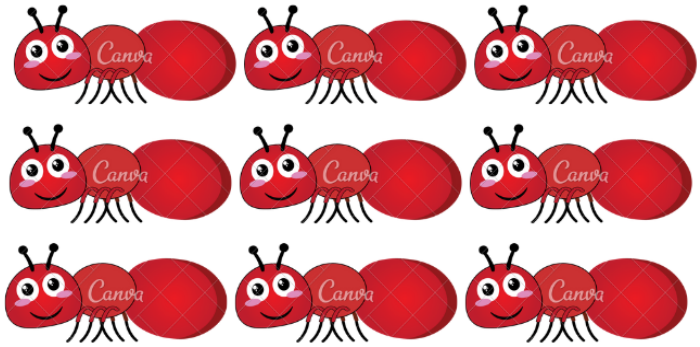

9-6 = 3

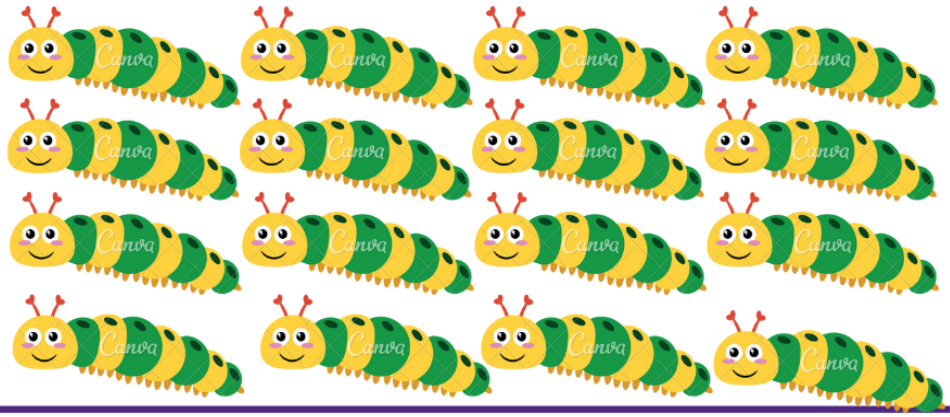

16-4 = 12

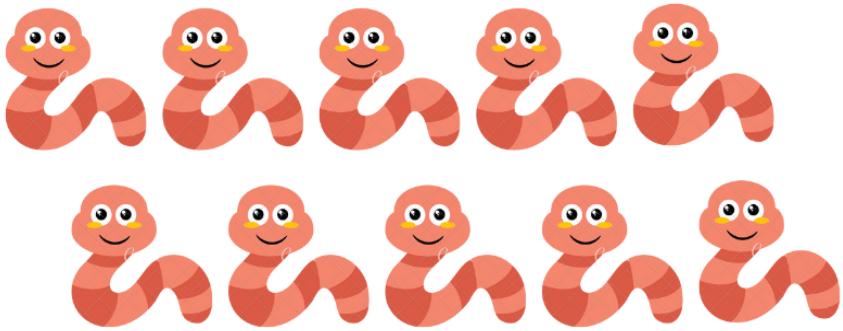

10-6 = 4

Copyright © smarteducation.au