# SUBTRACTION

Subtract and write the correct answer in the box.

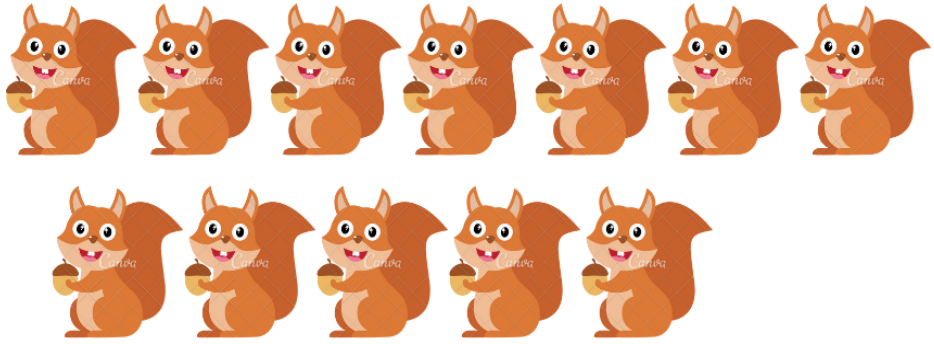

12-8 =

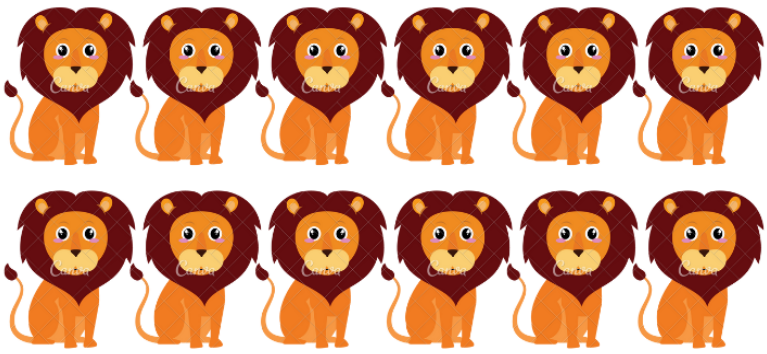

12-7 =

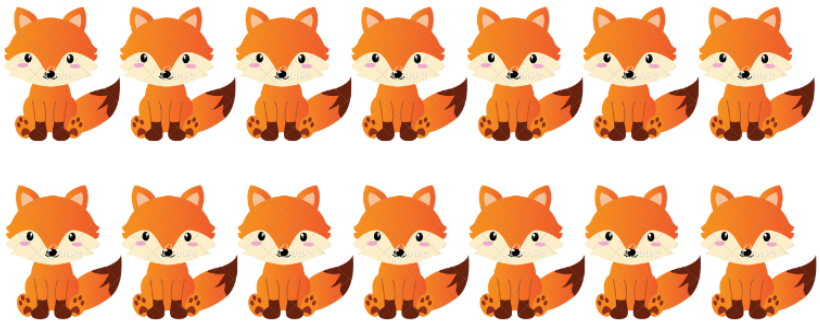

14-6 =

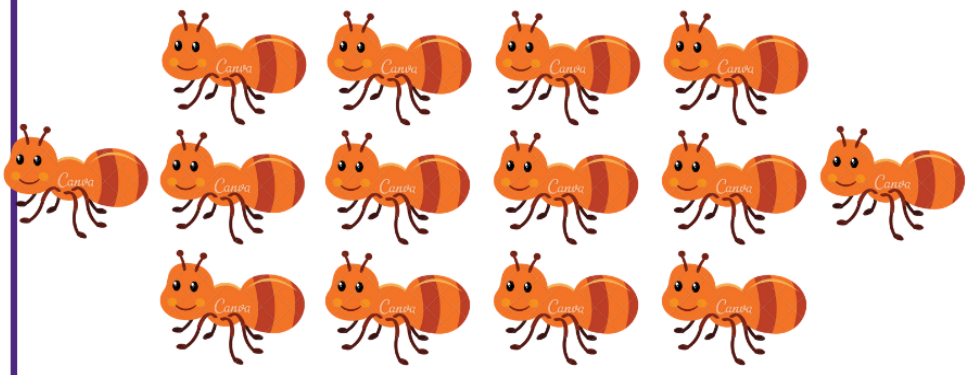

14-3 =

Copyright © smarteducation.au

# SUBTRACTION

Subtract and write the correct answer in the box.

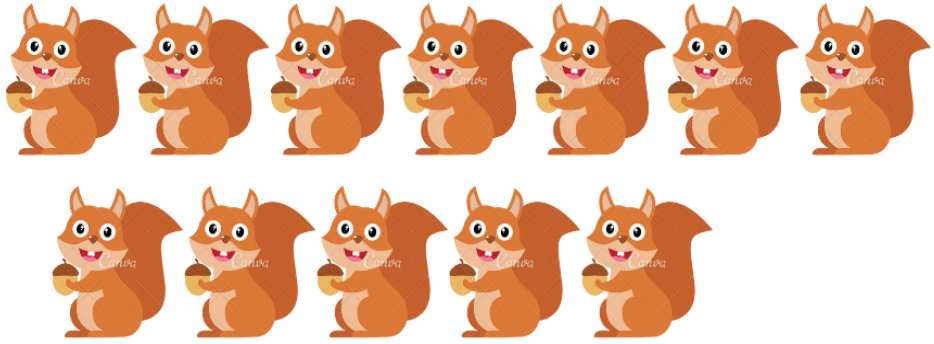

12-8 = 4

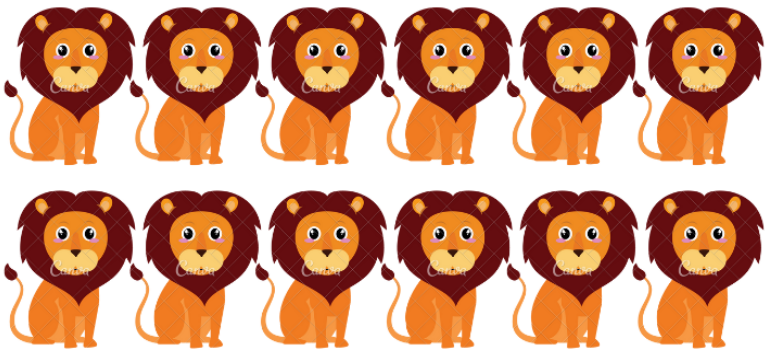

12-7 = 5

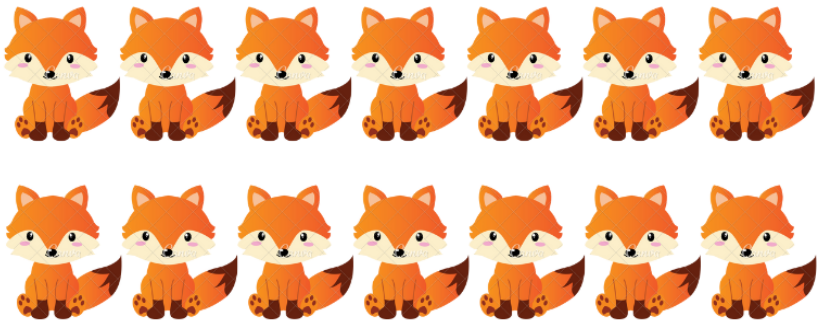

14-6 = 8

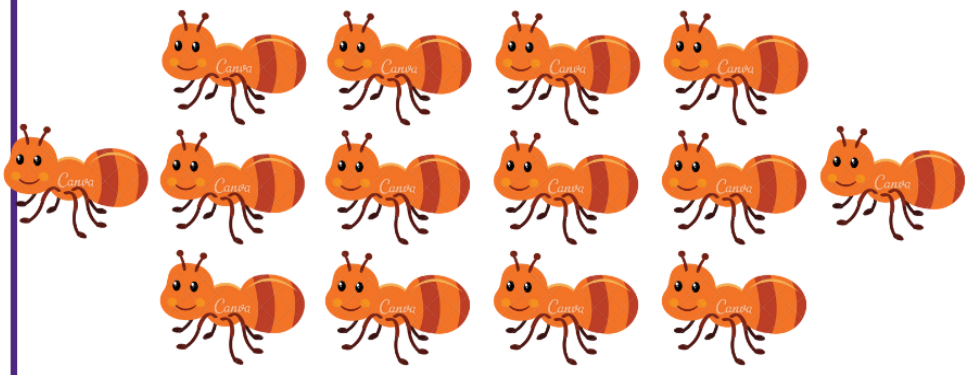

14-3 = 11

Copyright © smarteducation.au