SUBTRACTION

Subtract and write the correct answer in the box.

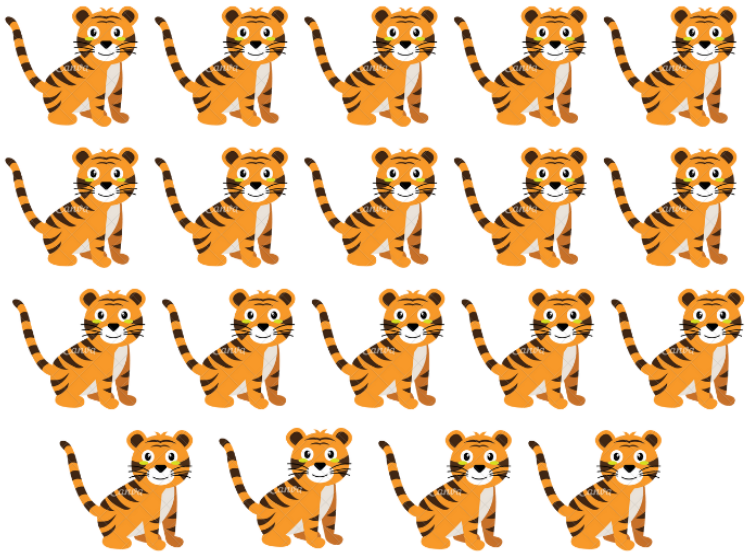

19-14 =

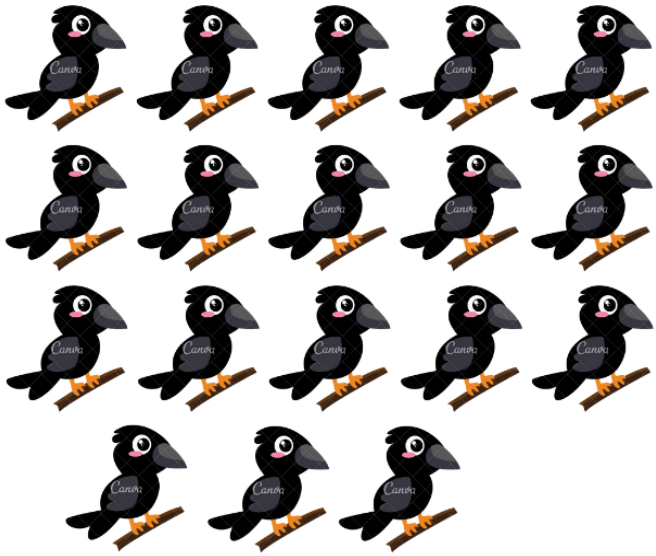

18-10 =

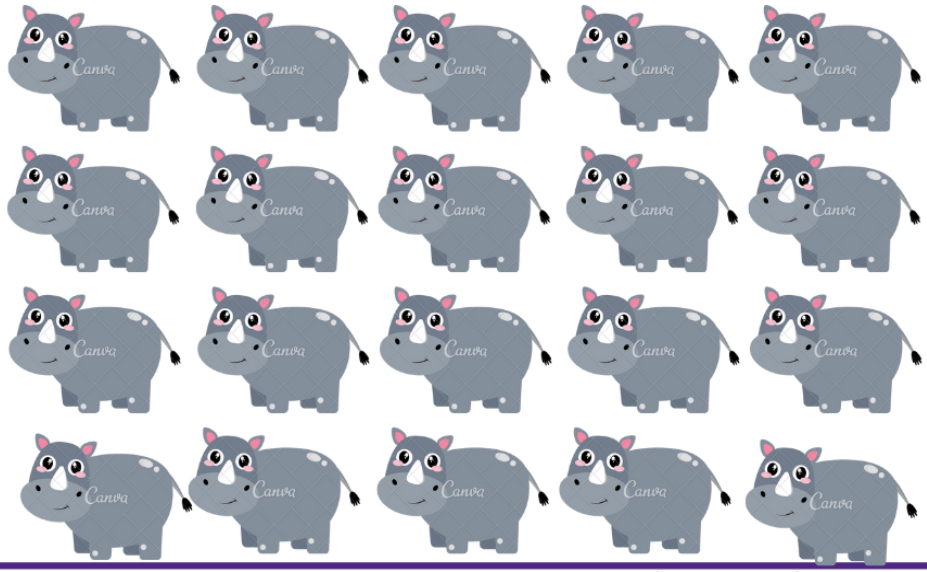

20-11 =

Copyright © smarteducation.au

SUBTRACTION

Subtract and write the correct answer in the box.

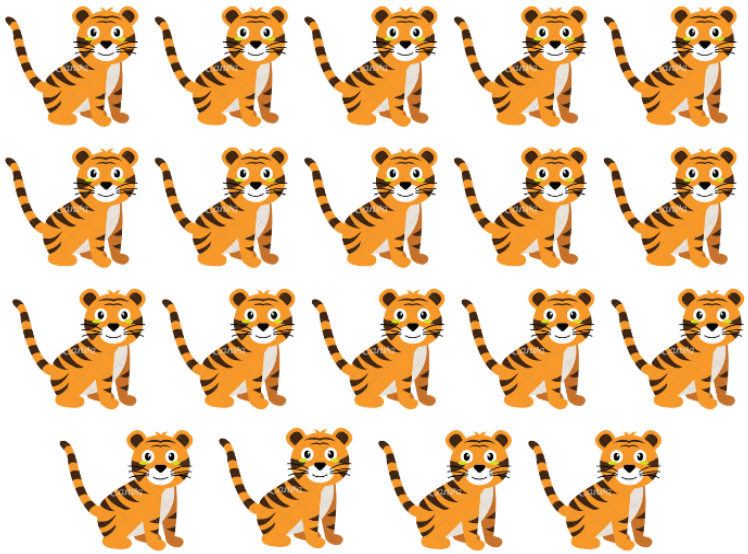

19-

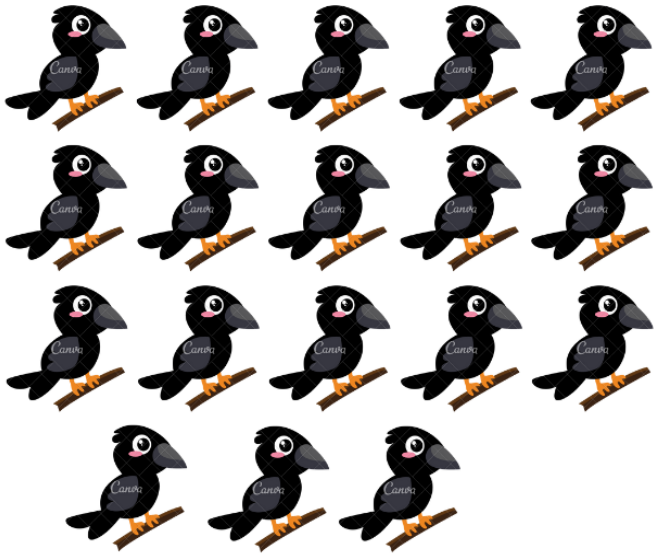

14 = 5

18-

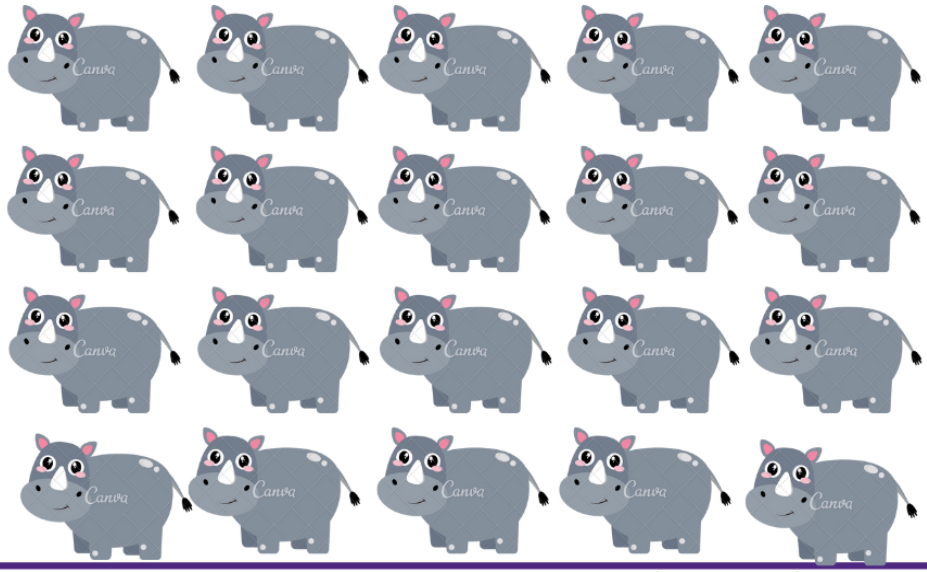

10 = 8

20-11 = 9

Copyright © smarteducation.au