SUBTRACTION

Subtract and write the correct answer in the box.

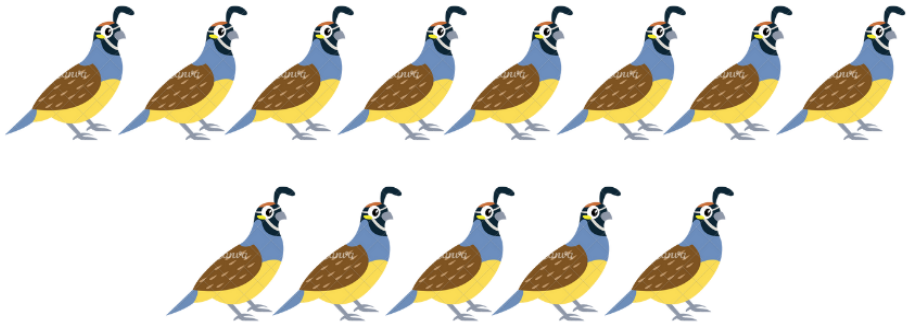

13-12 =

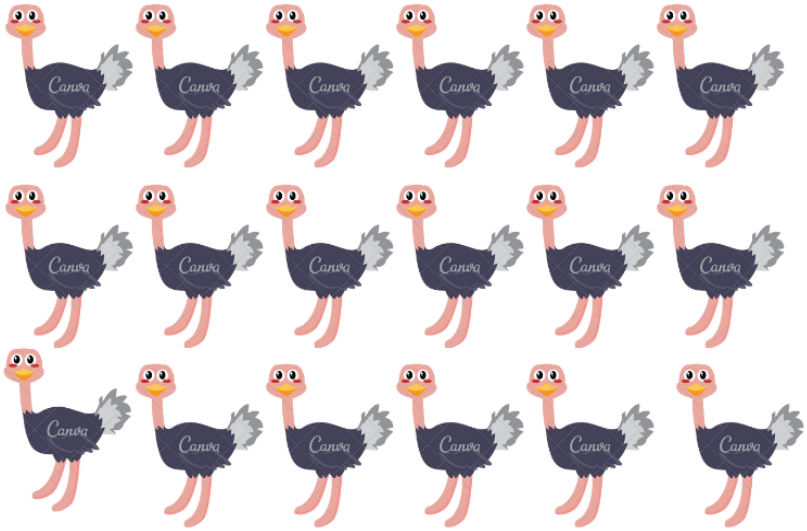

18-13 =

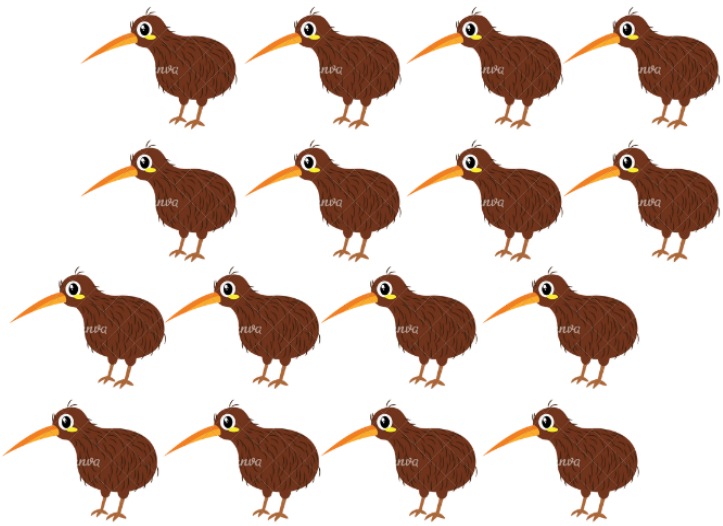

16-10 =

Copyright © smarteducation.au

SUBTRACTION

Subtract and write the correct answer in the box.

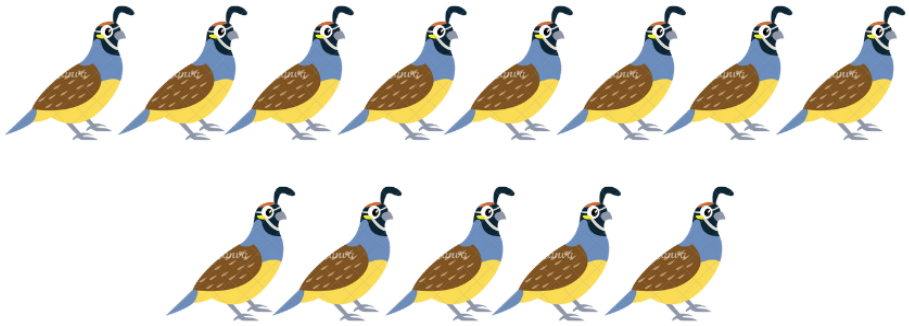

13-12 = 1

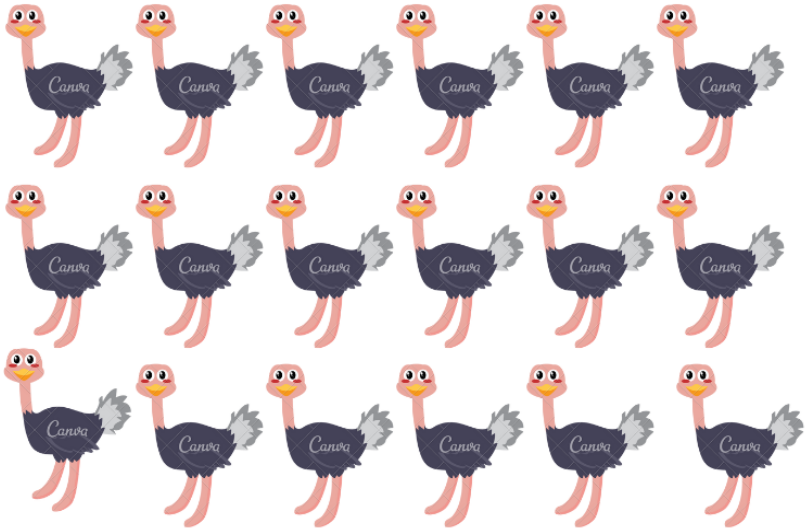

18-13 = 5

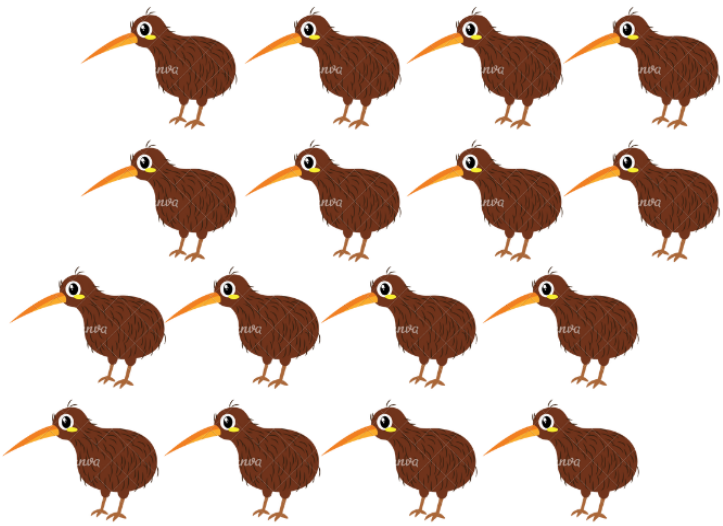

16-10 = 6

Copyright © smarteducation.au