SUBTRACTION

Subtract and write the correct answer in the box.

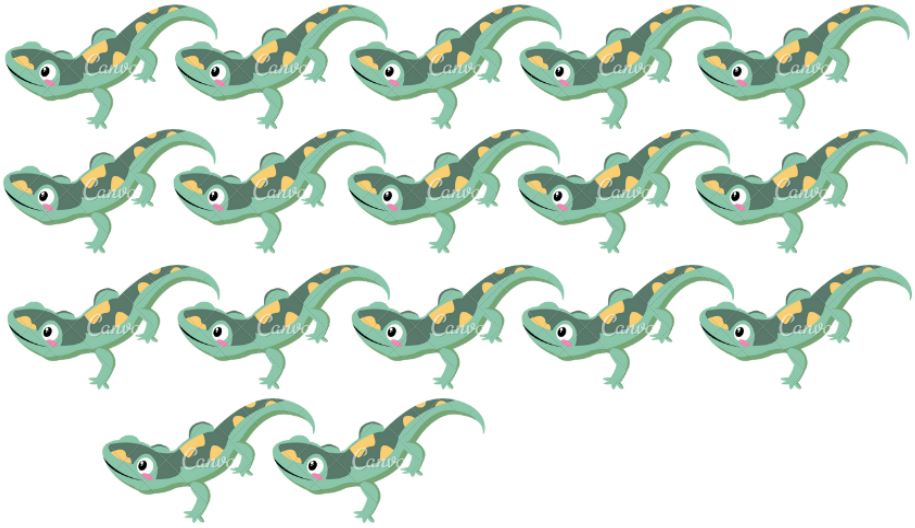

17-10 =

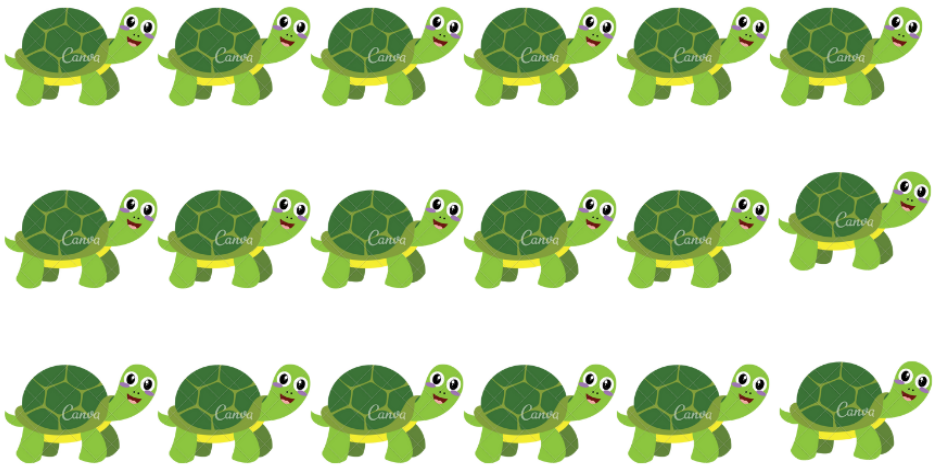

18-13 =

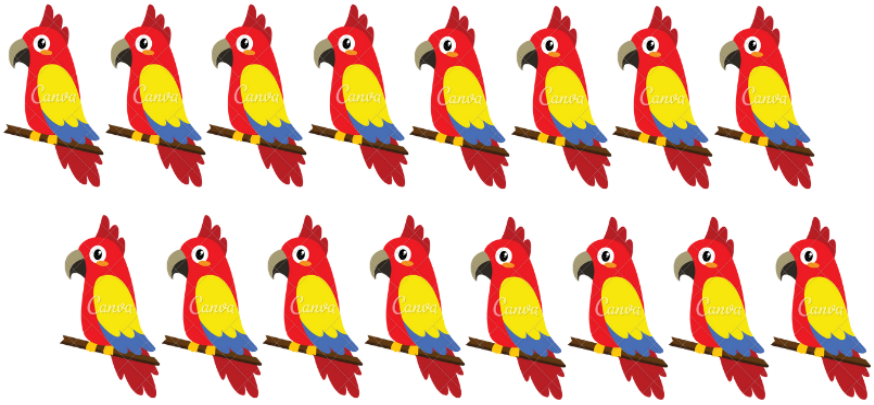

16-10 =

Copyright © smarteducation.au

SUBTRACTION

Subtract and write the correct answer in the box.

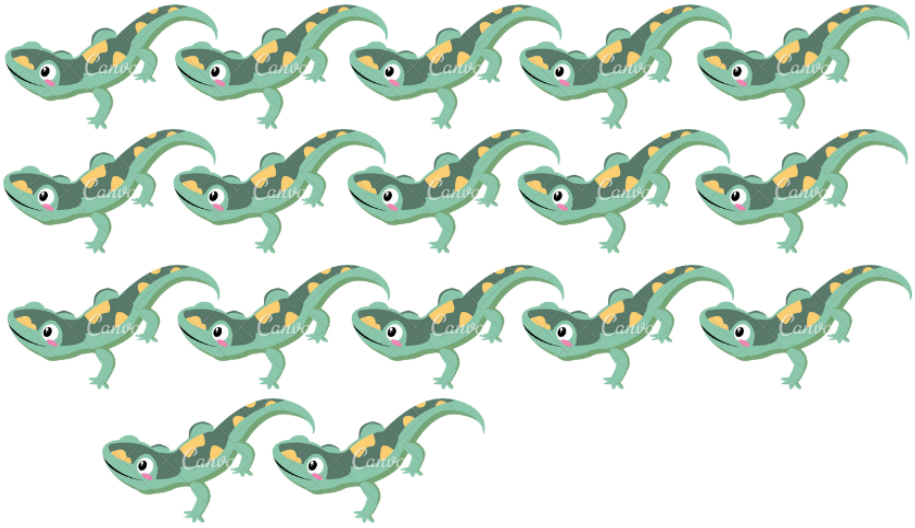

17-

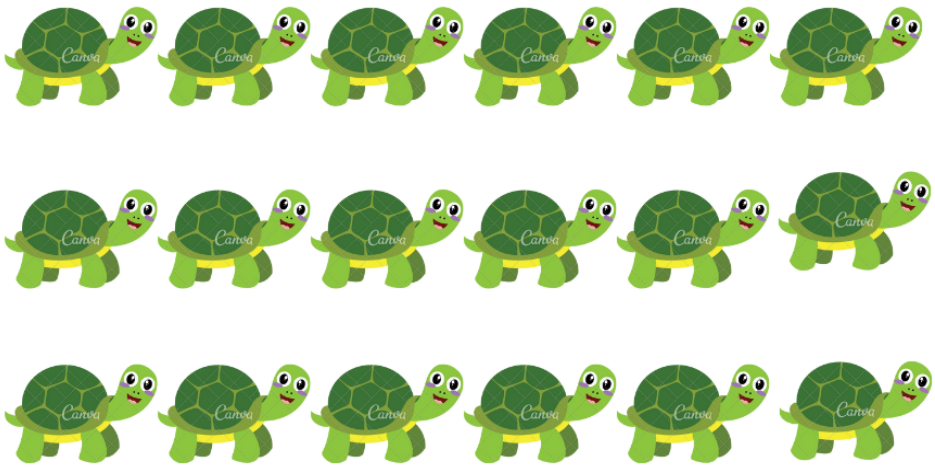

10 = 7

18-

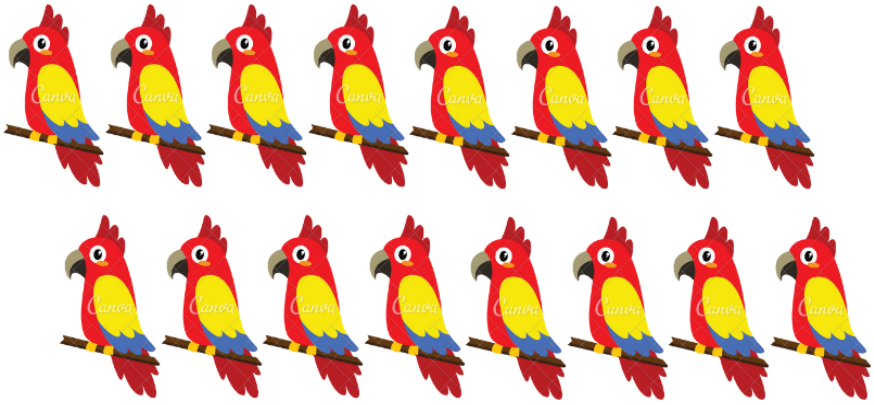

13 = 5

16-10 = 6

Copyright © smarteducation.au