SUBTRACTION

Subtract and write the correct answer in the box.

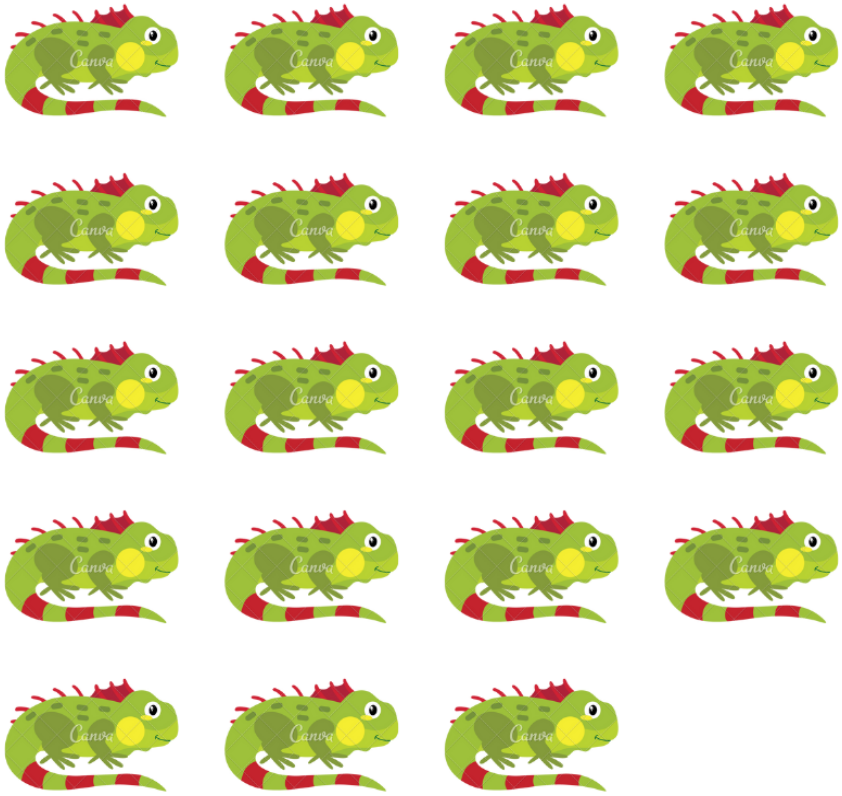

19-5 =

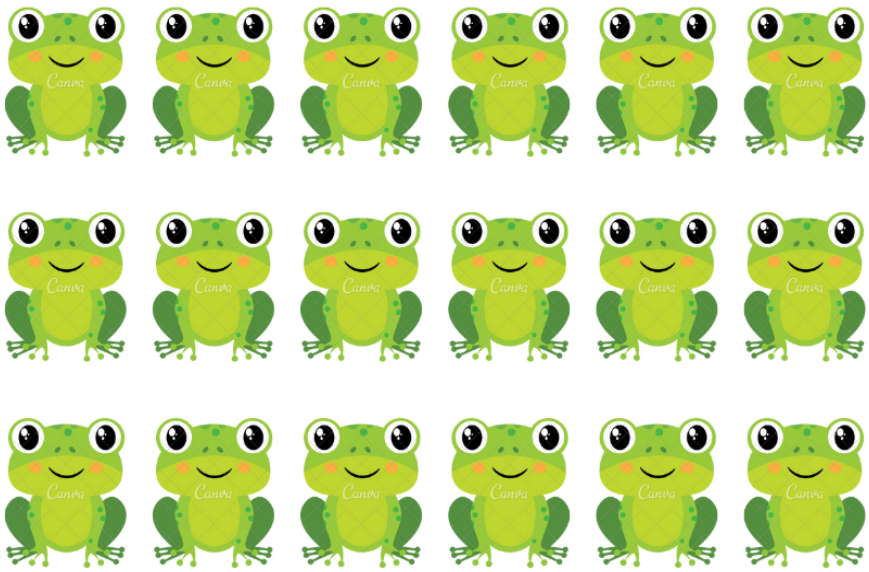

18-10 =

Copyright © smarteducation.au

SUBTRACTION

Subtract and write the correct answer in the box.

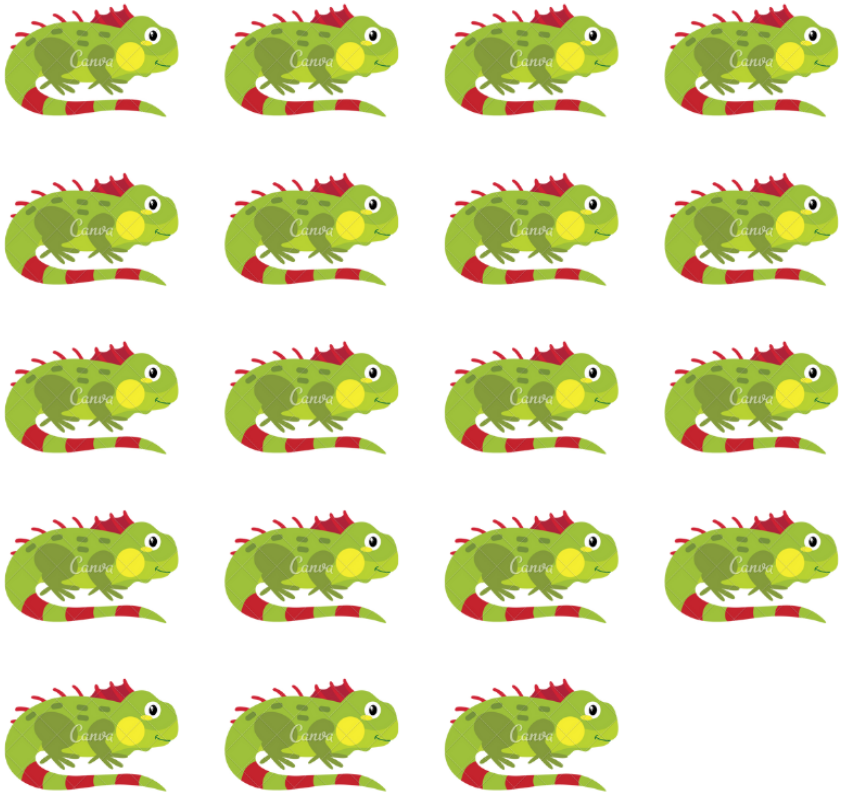

19-

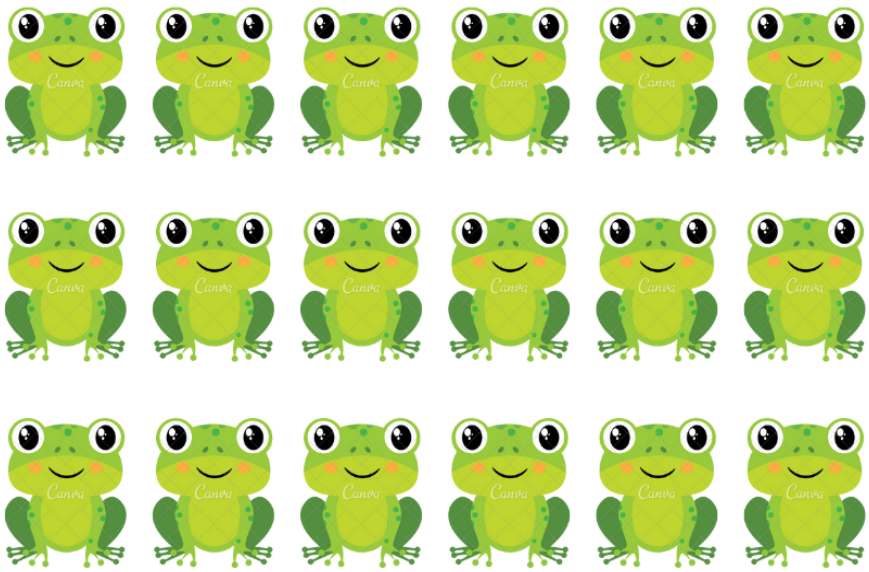

5 = 14

18-10 = 8

Copyright © smarteducation.au