SUBTRACTION

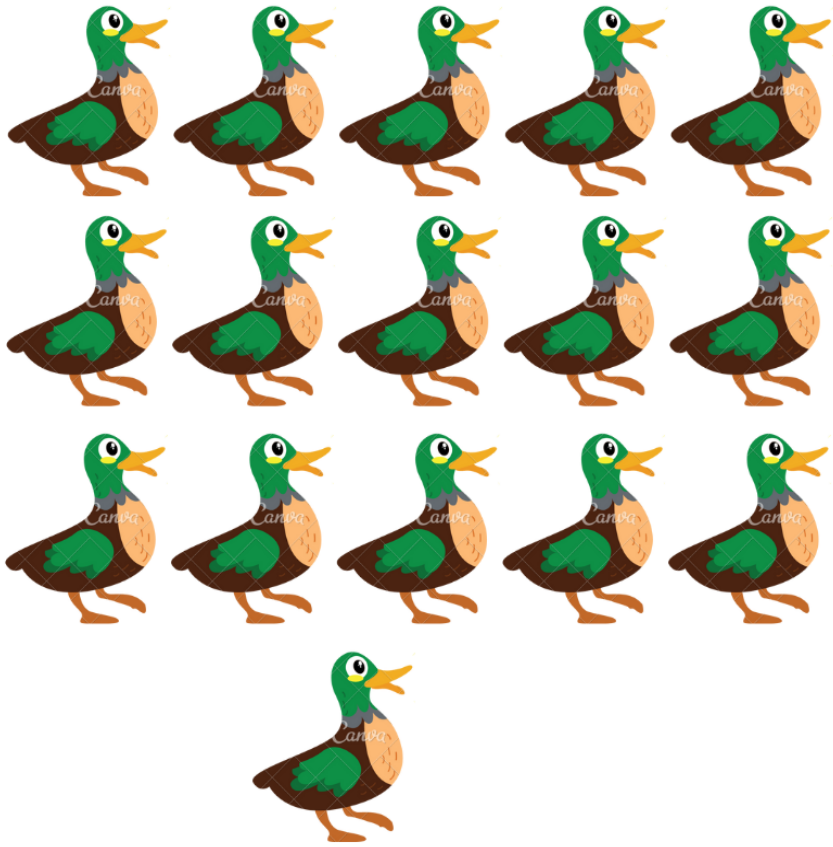

Subtract and write the correct answer in the box.

16-5 =

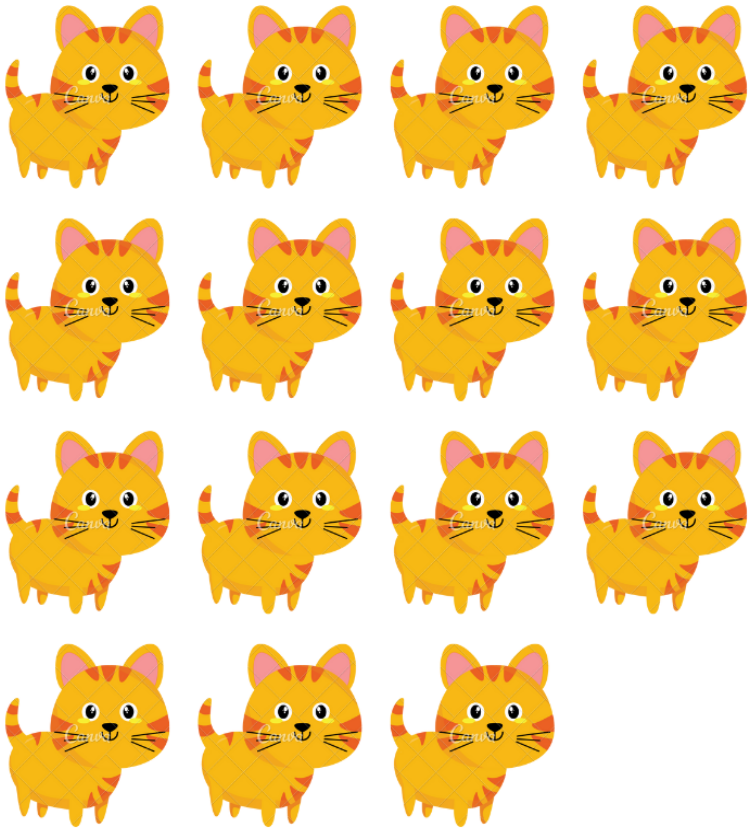

15-10 =

Copyright © smarteducation.au

SUBTRACTION

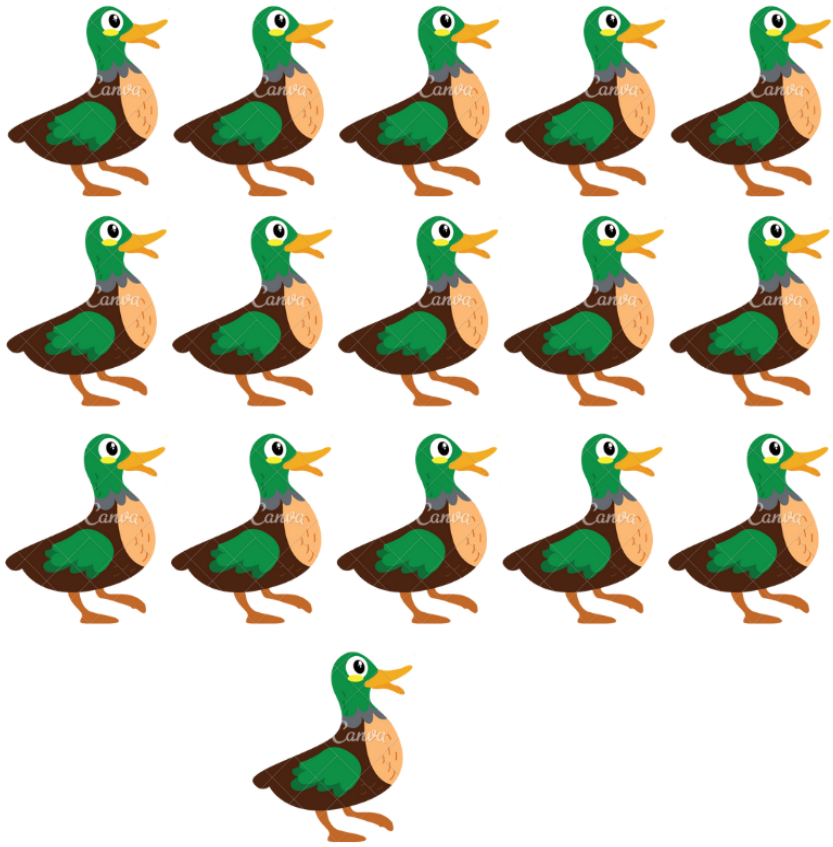

Subtract and write the correct answer in the box.

16-

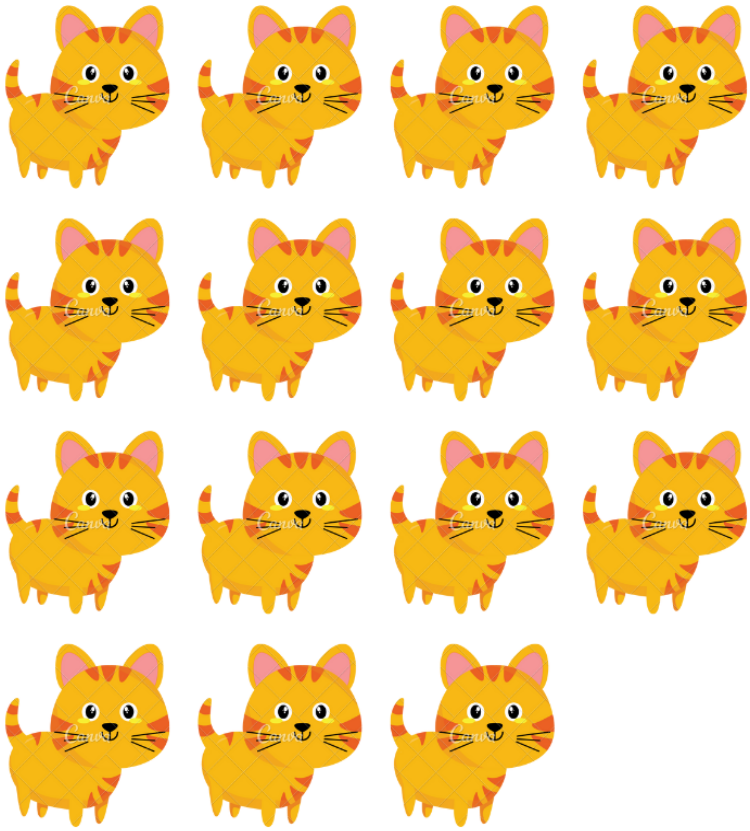

5 = 11

15-10 = 5

Copyright © smarteducation.au