SUBTRACTION

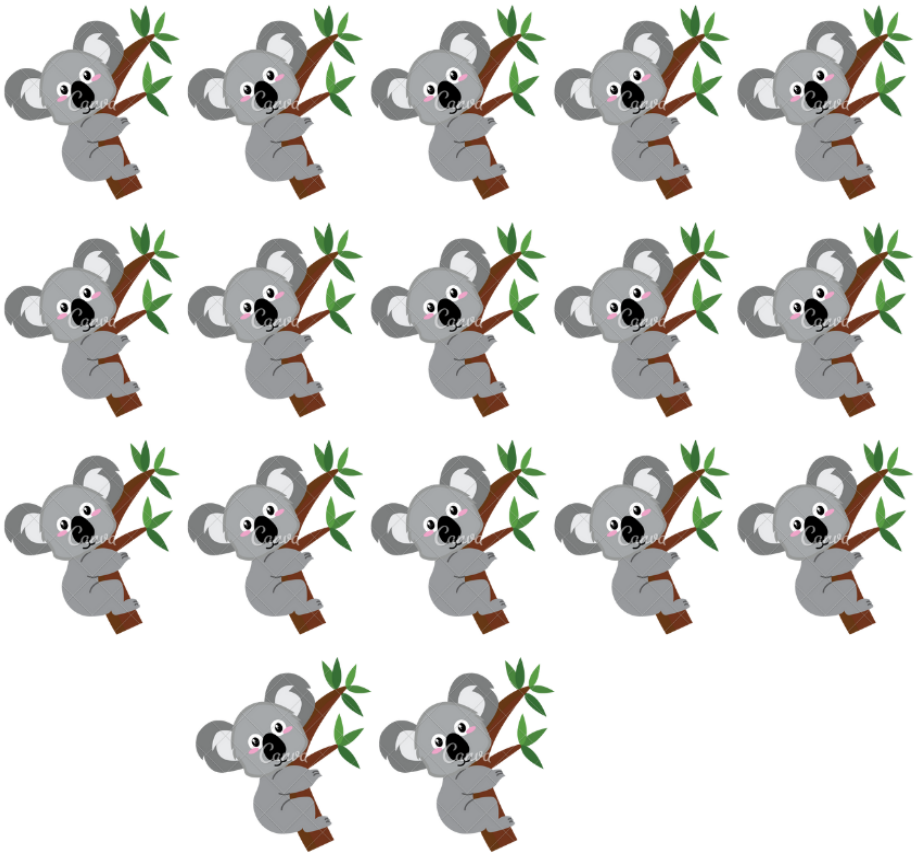

Subtract and write the correct answer in the box.

17-8 =

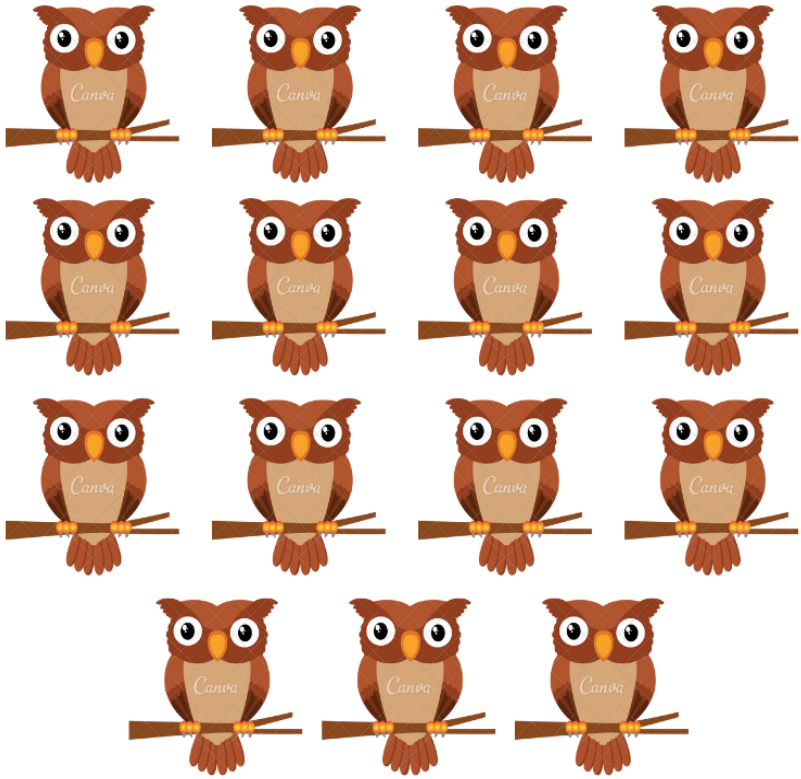

15-12 =

Copyright © smarteducation.au

SUBTRACTION

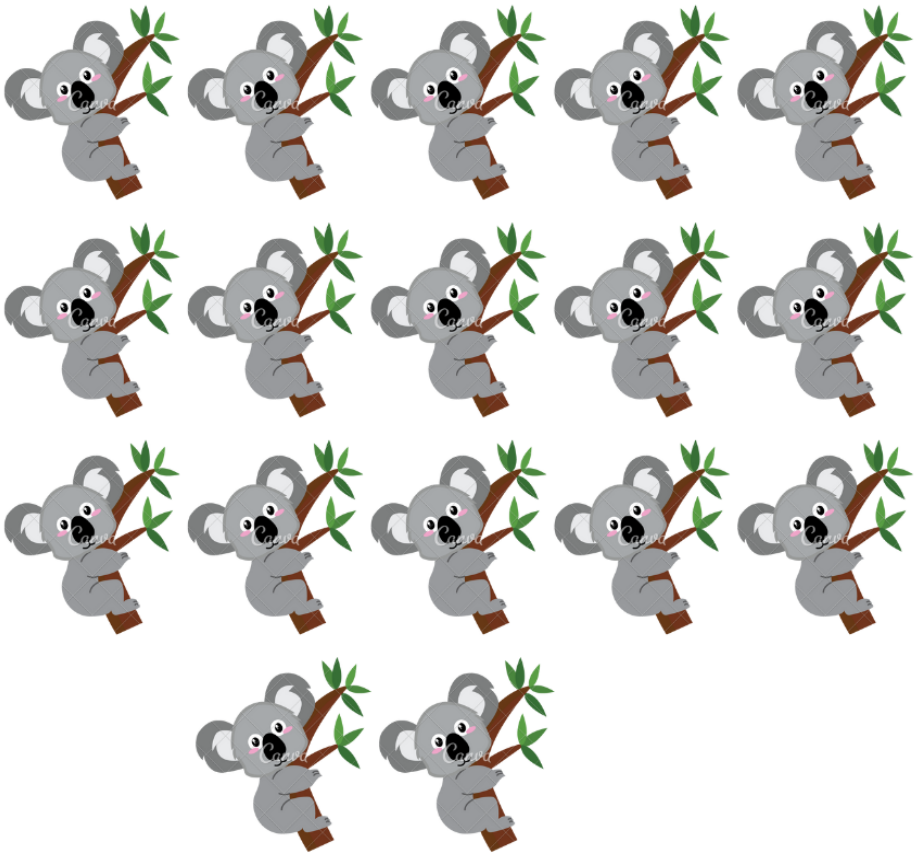

Subtract and write the correct answer in the box.

17-8 = 9

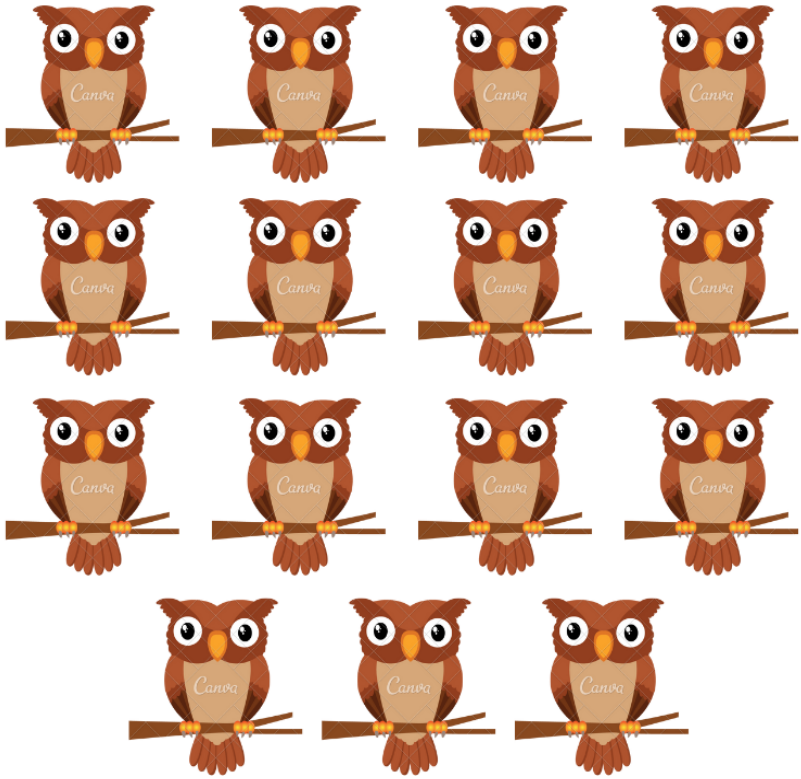

15-12 = 3

Copyright © smarteducation.au