


Name _____

Date _____


ADDITION TO 10

Count the pictures. Add and write the correct sum in the box.




8 pink and blue cans arranged in two rows of four.

+




1 pink and blue can.

=




6 blue cans with a plus sign arranged in two rows of three.

+




2 blue cans with a plus sign.

=




3 orange notepads arranged in a row.

+




4 orange notepads arranged in two rows of two.

=



2 green backpacks arranged in a row.

+



4 green backpacks arranged in two rows of two.

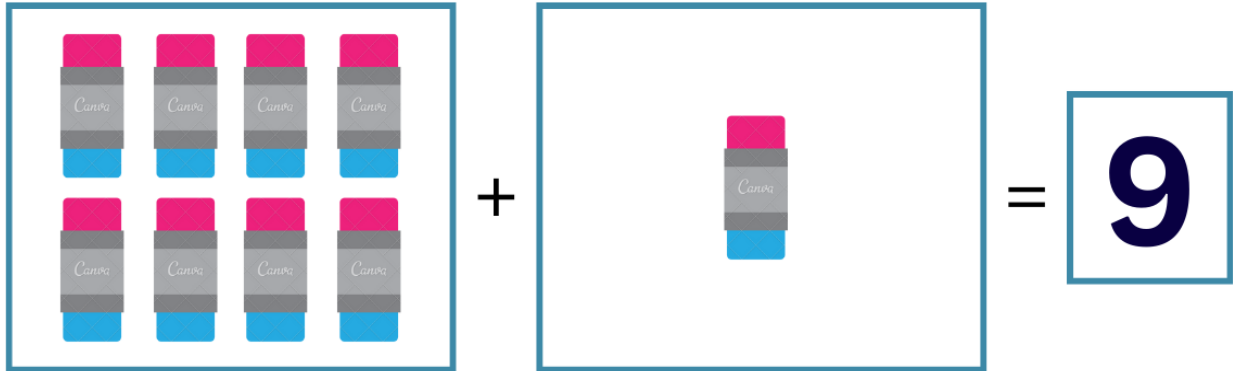
=

Name _____

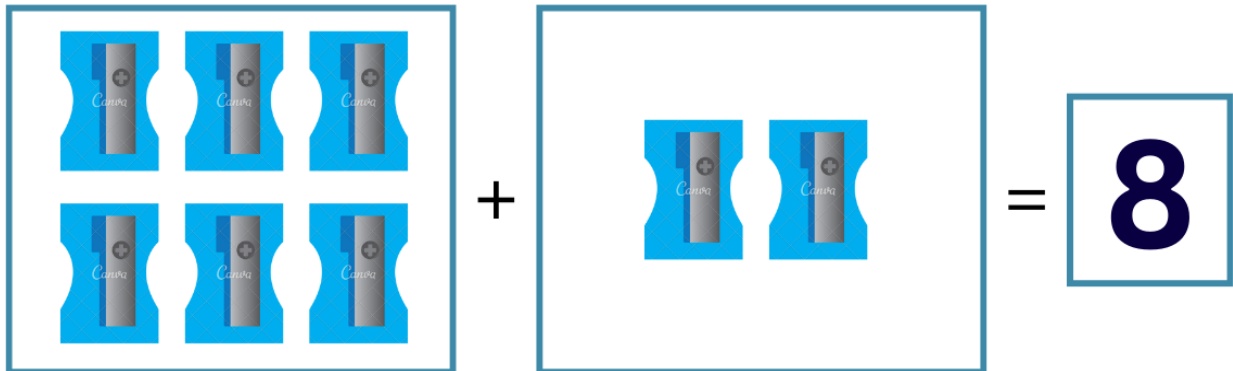
Date _____

ADDITION TO 10

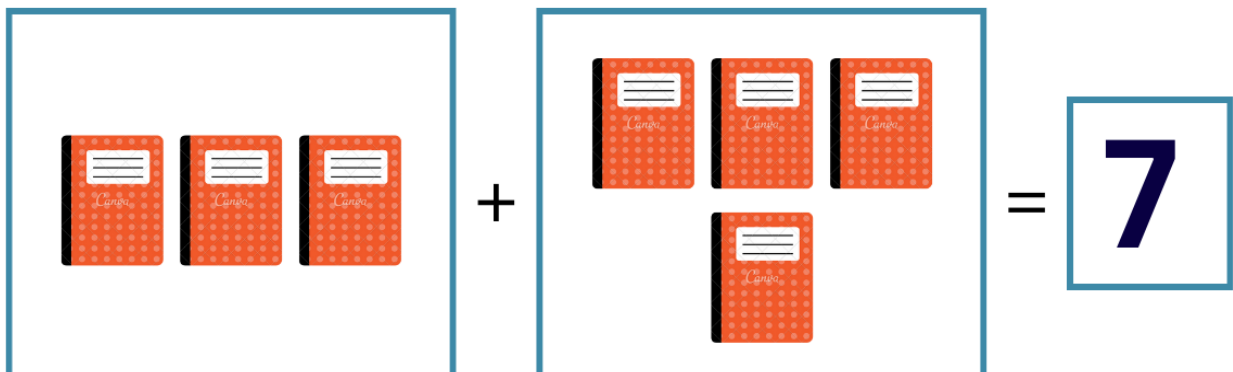
Count the pictures. Add and write the correct sum in the box.




A box containing 8 cans (4 in the top row, 4 in the bottom row) and another box containing 1 can. The sum 9 is written in a box to the right.

$$8 + 1 = 9$$


A box containing 6 pencils (3 in the top row, 3 in the bottom row) and another box containing 2 pencils. The sum 8 is written in a box to the right.

$$6 + 2 = 8$$


A box containing 3 notebooks and another box containing 4 notebooks (3 in the top row, 1 in the bottom row). The sum 7 is written in a box to the right.

$$3 + 4 = 7$$


A box containing 2 backpacks and another box containing 4 backpacks (2 in the top row, 2 in the bottom row). The sum 6 is written in a box to the right.

$$2 + 4 = 6$$