Name _____ Date _____

ADDITION TO 10

Count the pictures. Add and write the correct sum in the box.

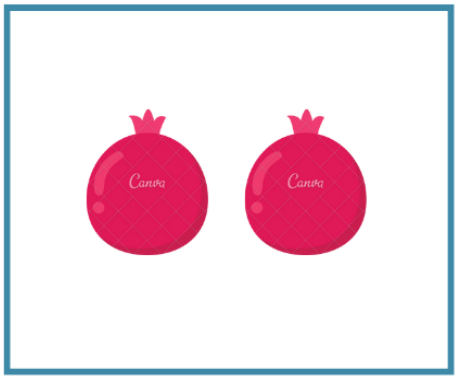

+

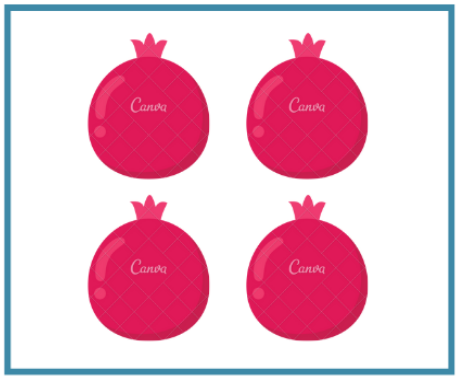

= ☐

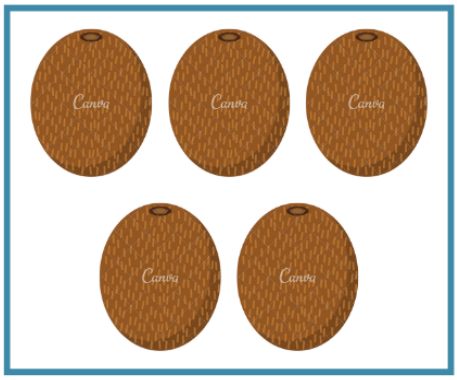

+

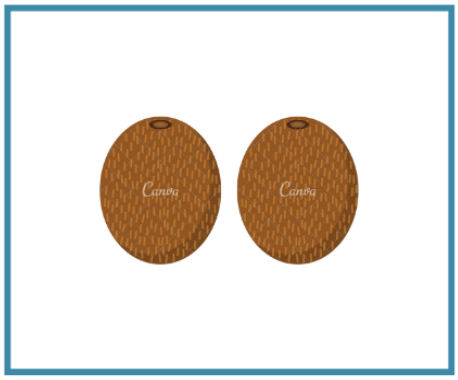

= ☐

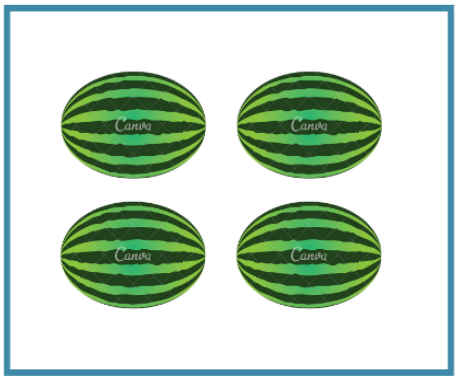

+

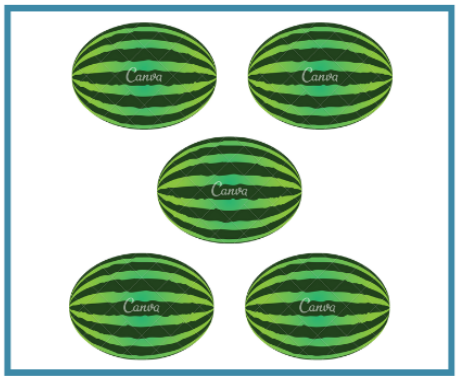

= ☐

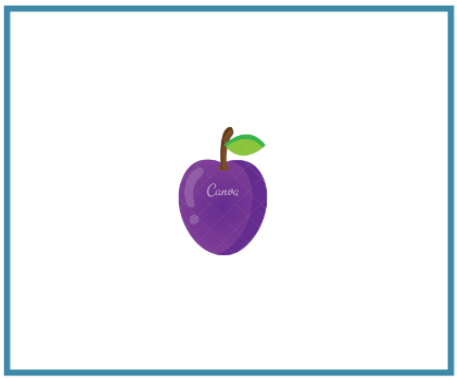

+

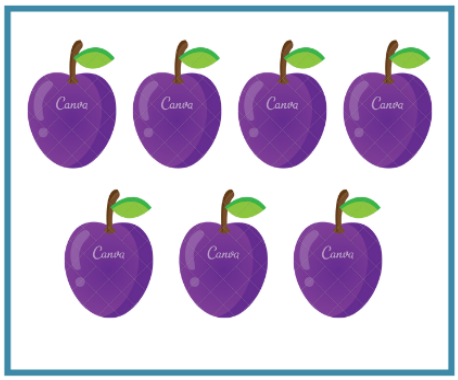

= ☐

Copyright © smarteducation.au

Name _____ Date _____

ADDITION TO 10

Count the pictures. Add and write the correct sum in the box.

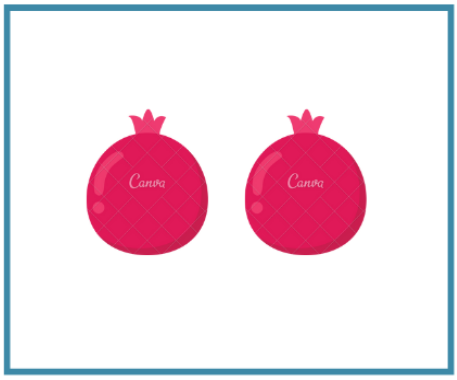

+

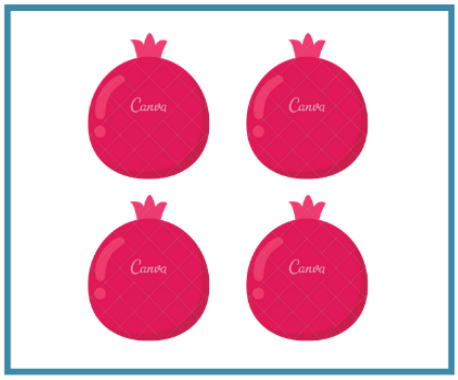

= 6

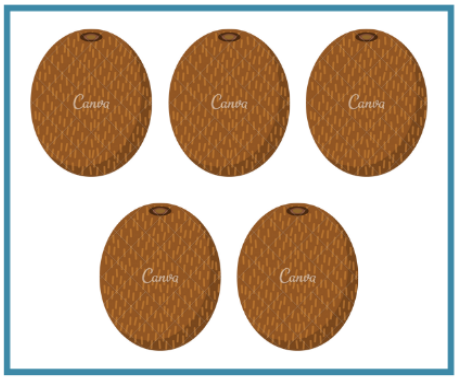

+

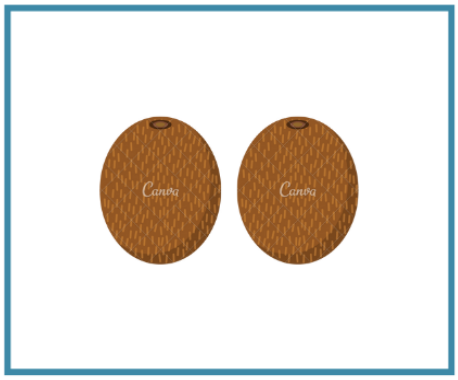

= 7

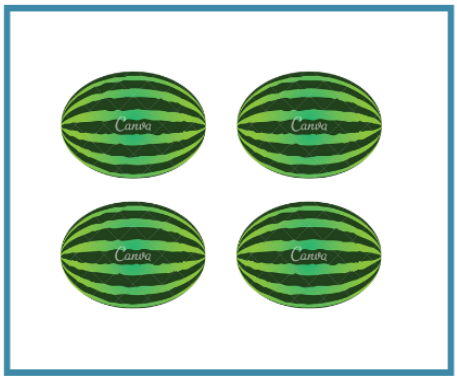

+

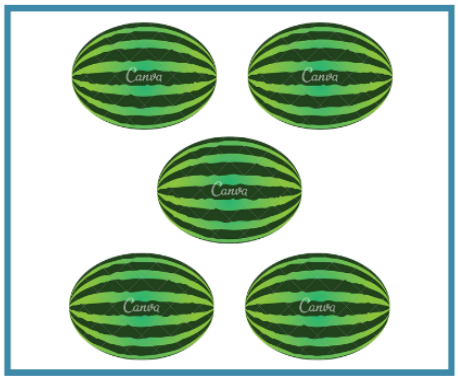

= 9

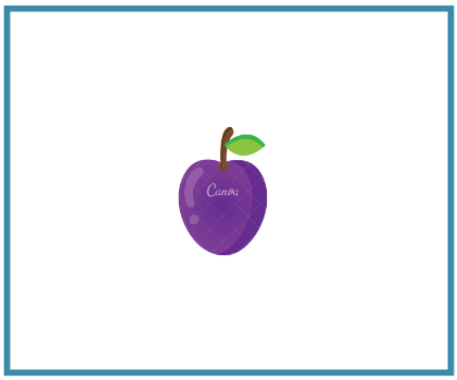

+

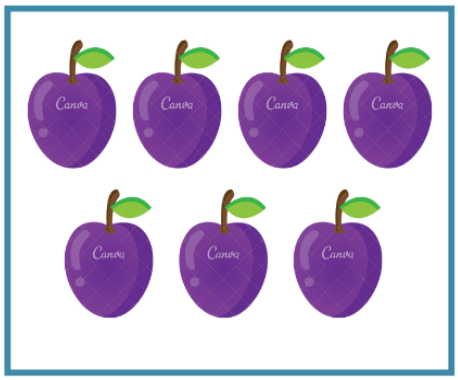

= 8

Copyright © smarteducation.au