


Name _____ Date _____


ADDITION TO 10

Count the pictures. Add and write the correct sum in the box.




Three orange math books with the word "MATH" and symbols for addition, subtraction, multiplication, and division.

+




Four orange math books with the word "MATH" and symbols for addition, subtraction, multiplication, and division.

=




Six purple notebooks with the name "Candice" and a list of items.

+




Two purple notebooks with the name "Candice" and a list of items.

=




Three red pencil sharpeners with the name "Candice" and a plus sign.

+




Three red pencil sharpeners with the name "Candice" and a plus sign.

=



Four white glue bottles with blue labels that say "GLUE" and the name "Candice".

+



Five white glue bottles with blue labels that say "GLUE" and the name "Candice".


=

Name _____

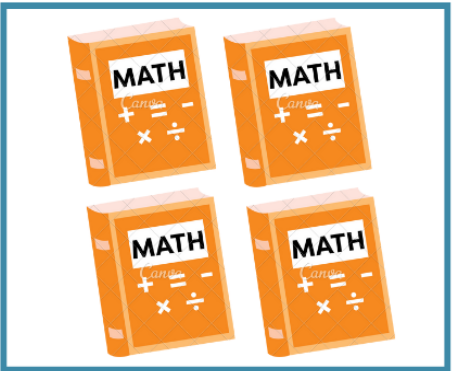
Date _____

ADDITION TO 10

Count the pictures. Add and write the correct sum in the box.




+




=

7




+




=

8

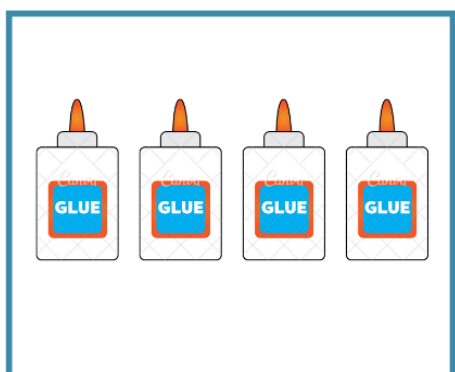


+

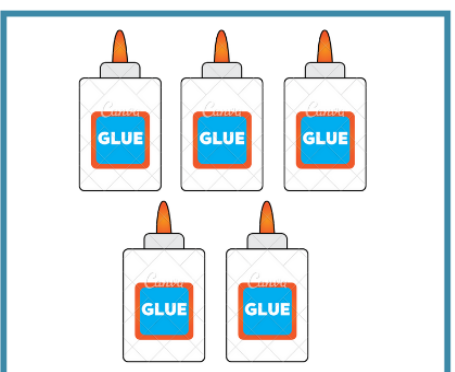


=

6



+



=

9