

Name _____


Date _____

ADDITION TO 15


Count the pictures. Add and write the correct sum in the box.




+




=




+



=



+




=

Name _____

Date _____


ADDITION TO 15

Count the pictures. Add and write the correct sum in the box.



10 red chili peppers arranged in two rows of five.


+



3 red chili peppers arranged in a single row.


=

13



6 yellow bell peppers arranged in two rows of three.


+



9 yellow bell peppers arranged in three rows: two rows of three and one row of two.


=

14



4 green leafy vegetables arranged in two rows of two.

+



7 green leafy vegetables arranged in three rows: two rows of three and one row of one.

=

11