Name _____ Date _____

ADDITION TO 5

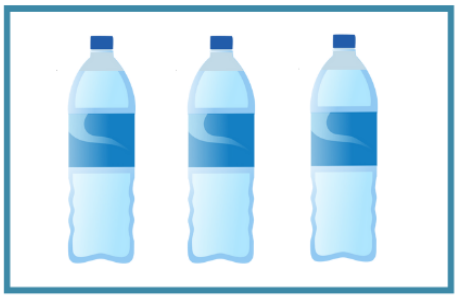

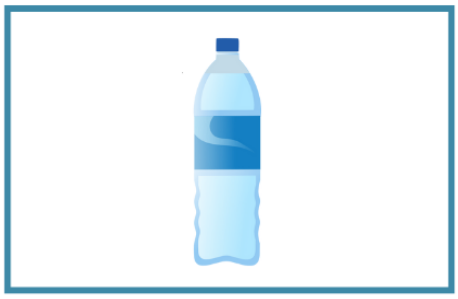

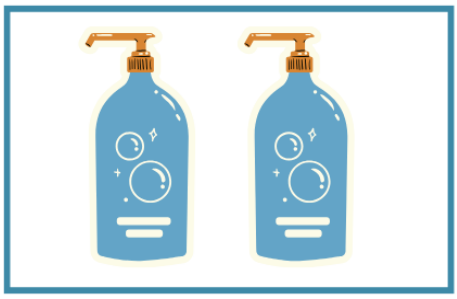

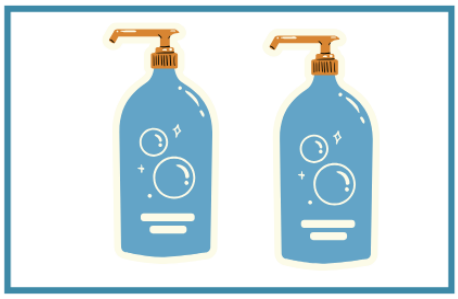

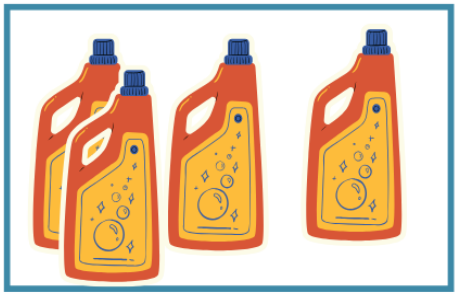

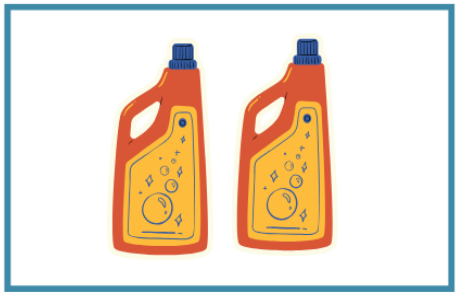

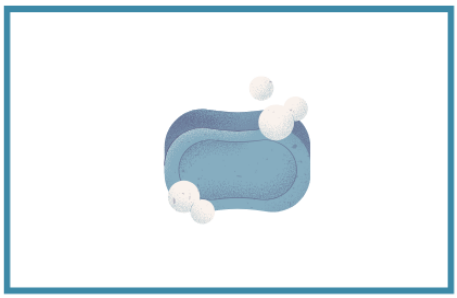

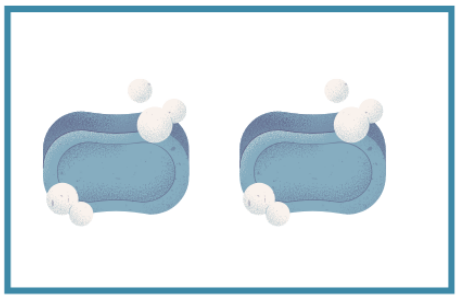

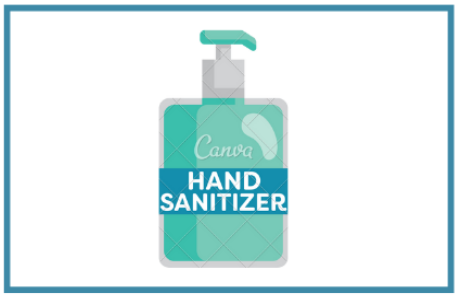

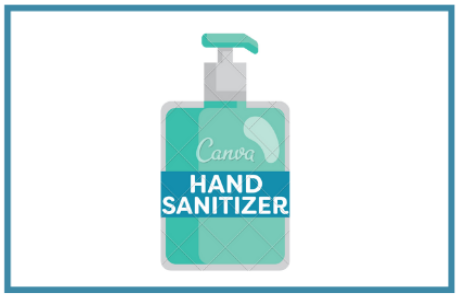

Count the pictures. Add and write the correct sum in the box.

Copyright © smarteducation.au

Name _____ Date _____

ADDITION TO 5

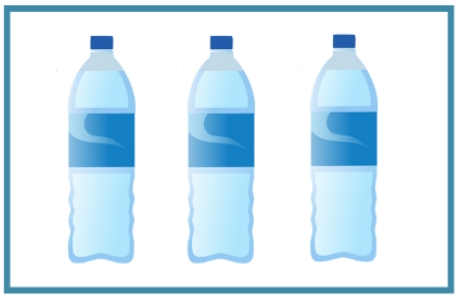

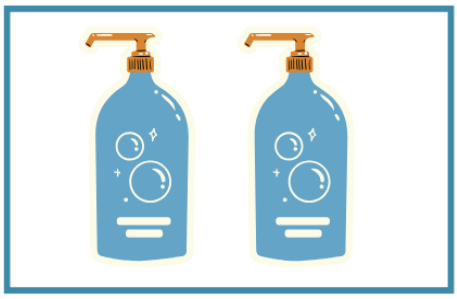

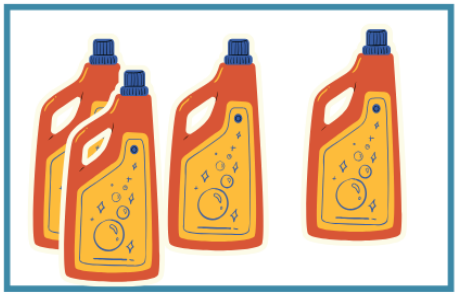

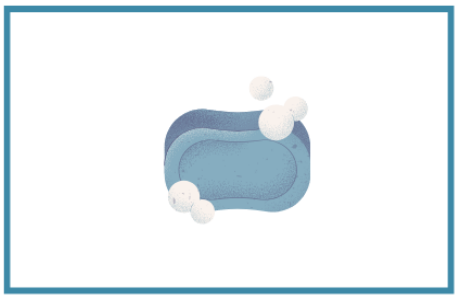

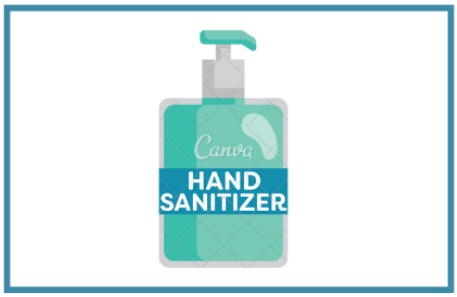

Count the pictures. Add and write the correct sum in the box.

Copyright © smarteducation.au