Name _____ Date _____

ADDITION TO 5

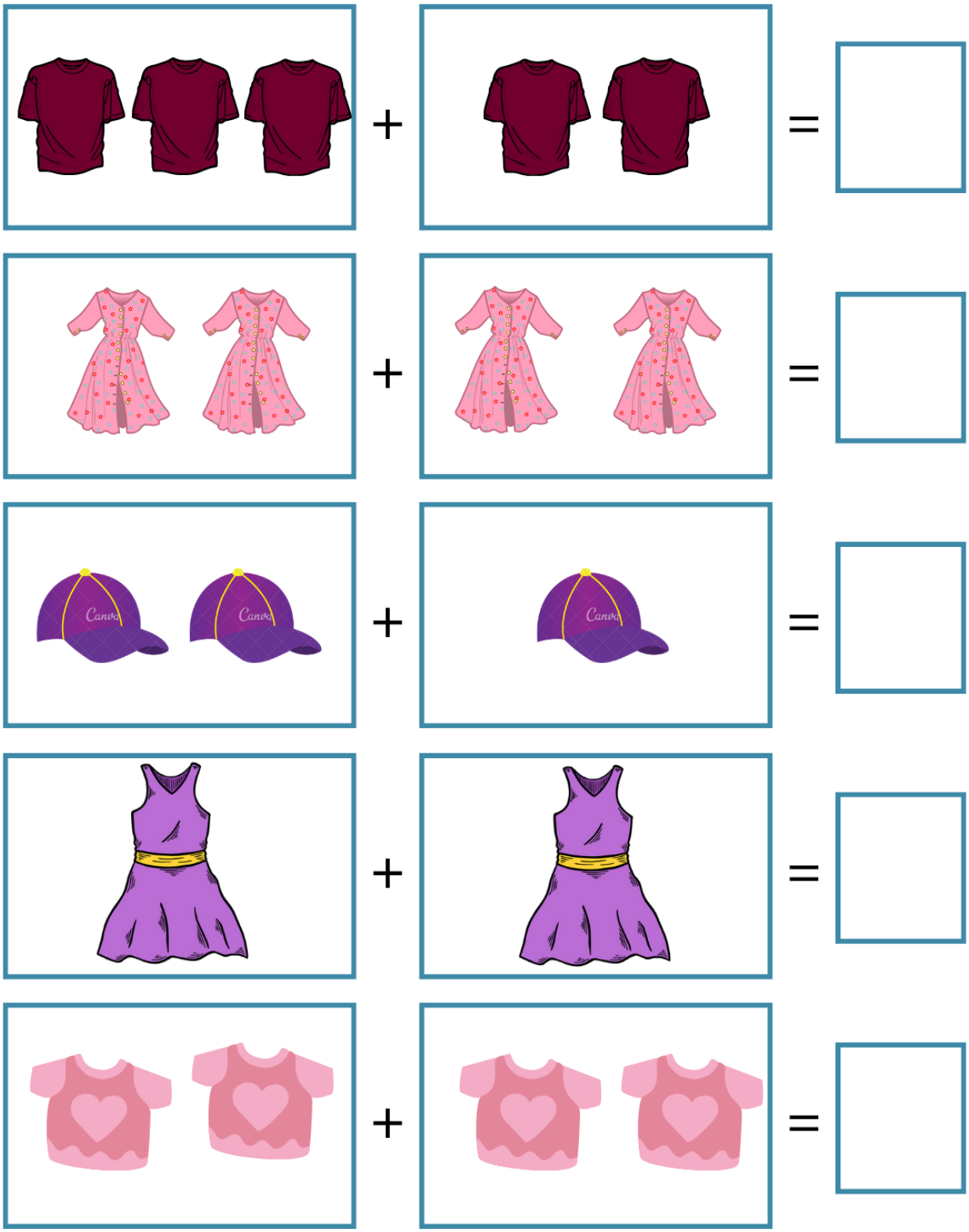

Count the pictures. Add and write the correct sum in the box.

Copyright © smarteducation.au

Name _____ Date _____

ADDITION TO 5

Count the pictures. Add and write the correct sum in the box.

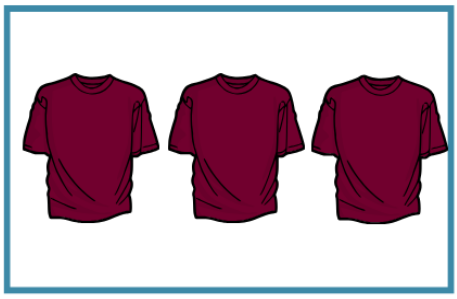
+
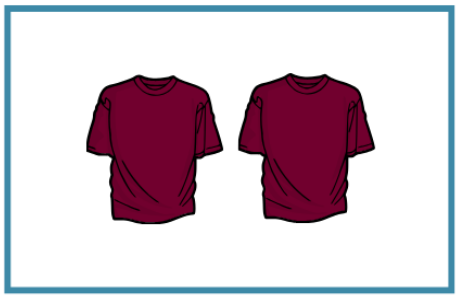
= 5

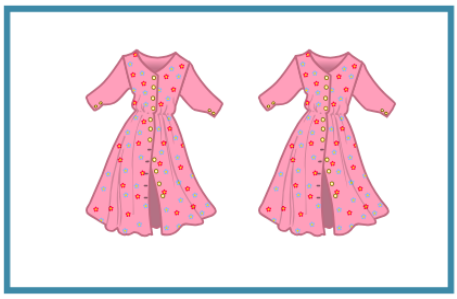
+
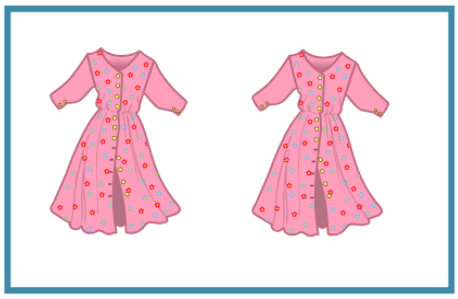
= 4

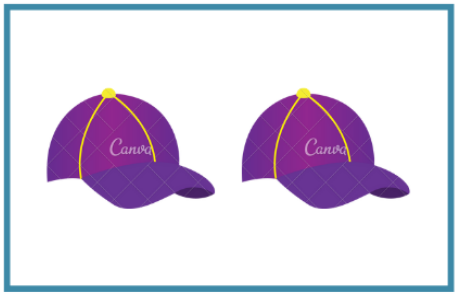
+
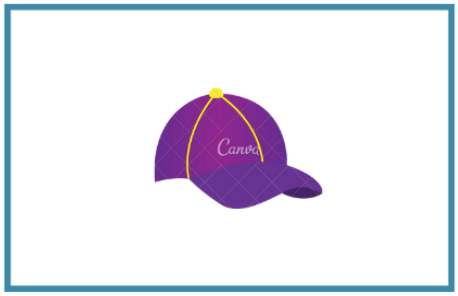
= 3

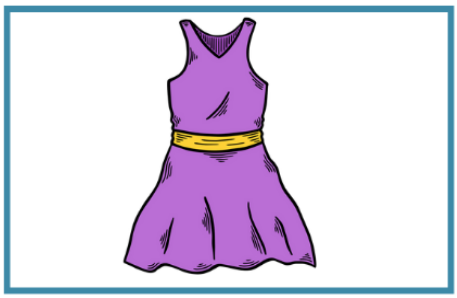
+
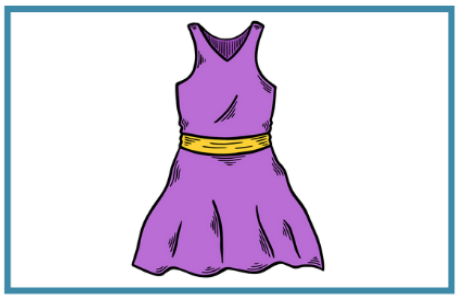
= 2

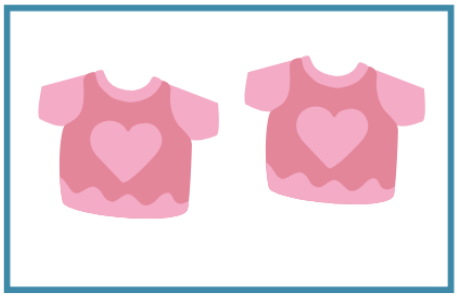
+
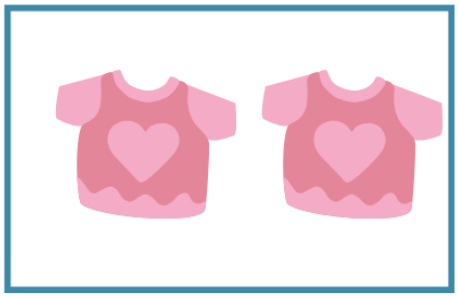
= 4

Copyright © smarteducation.au