Addition with Fruits

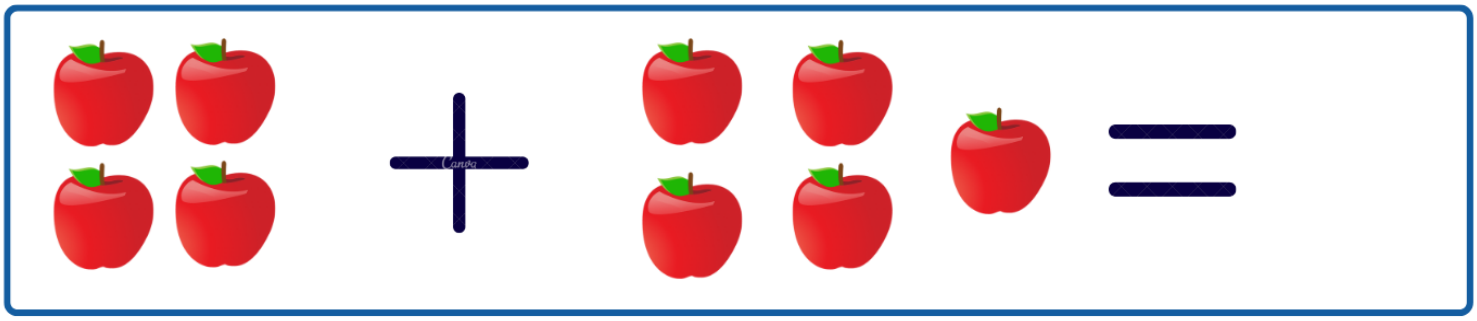

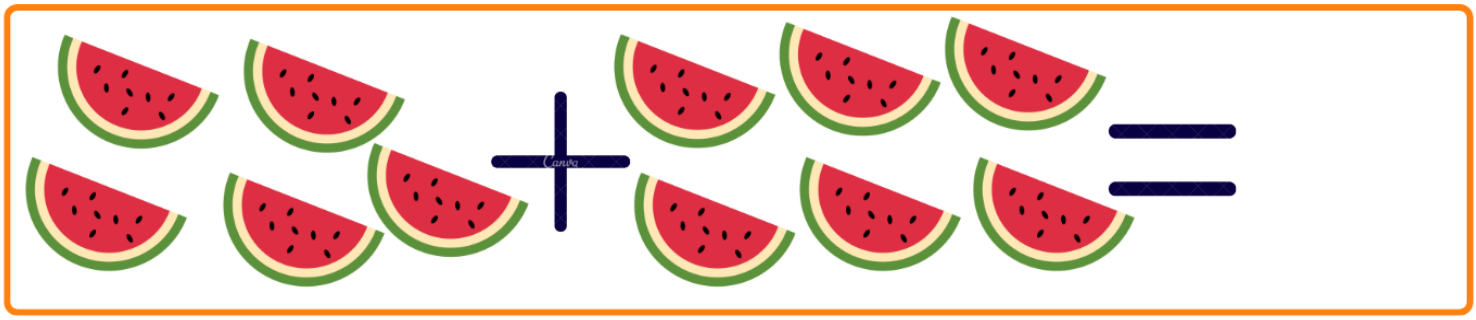

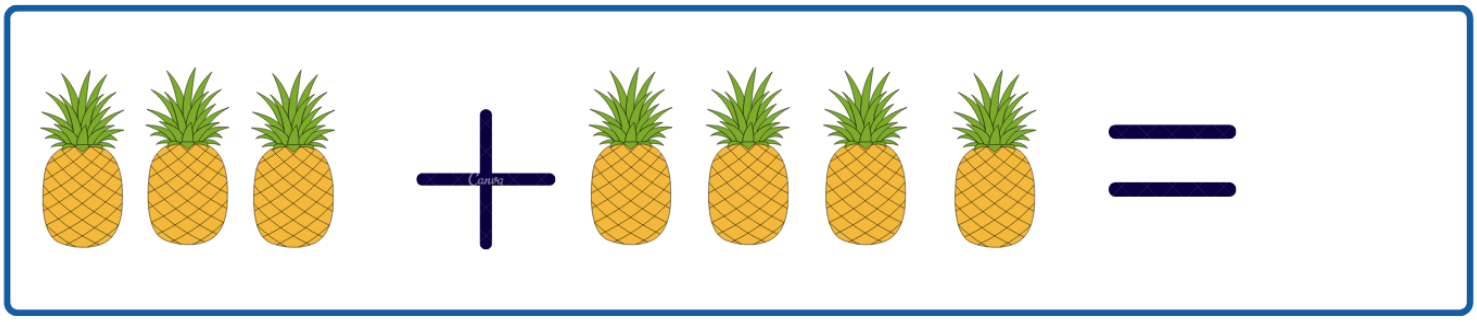

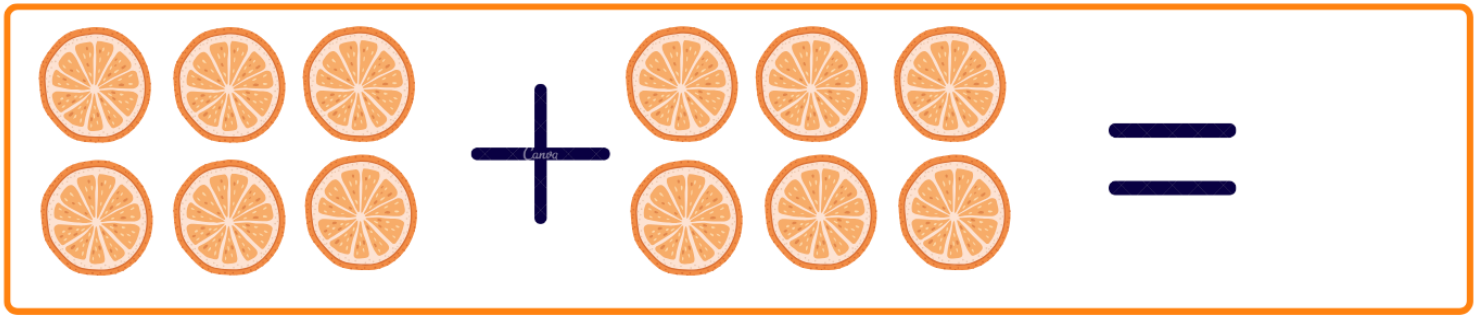

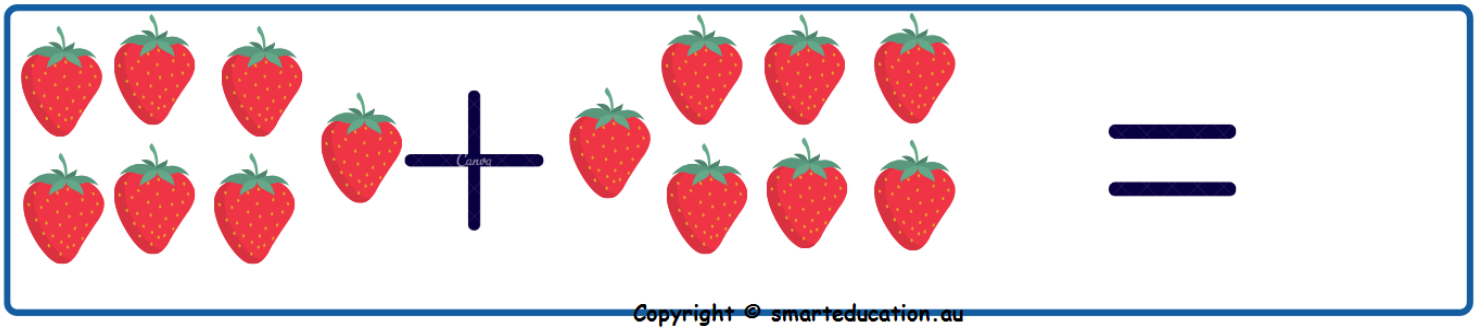

Add the objects in each box and write your answer after the equal sign.

Copyright © smarteducation.au

Addition with Fruits

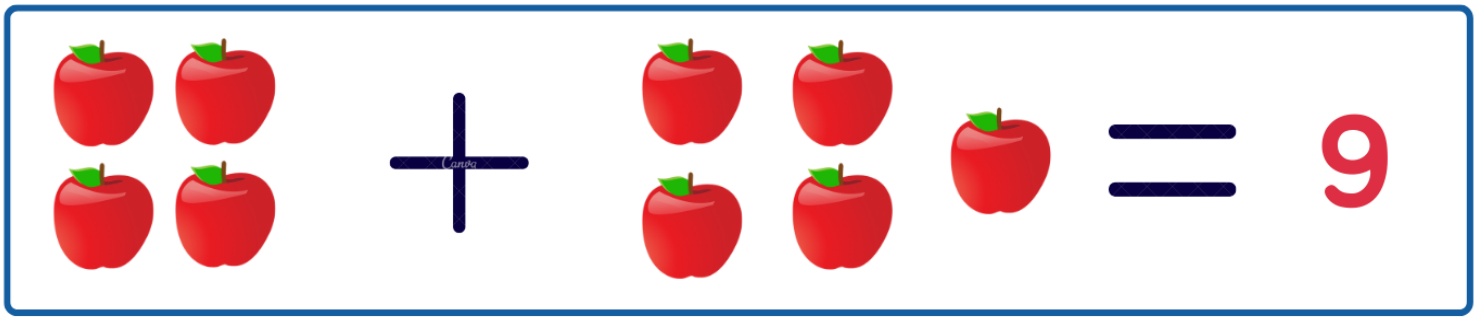

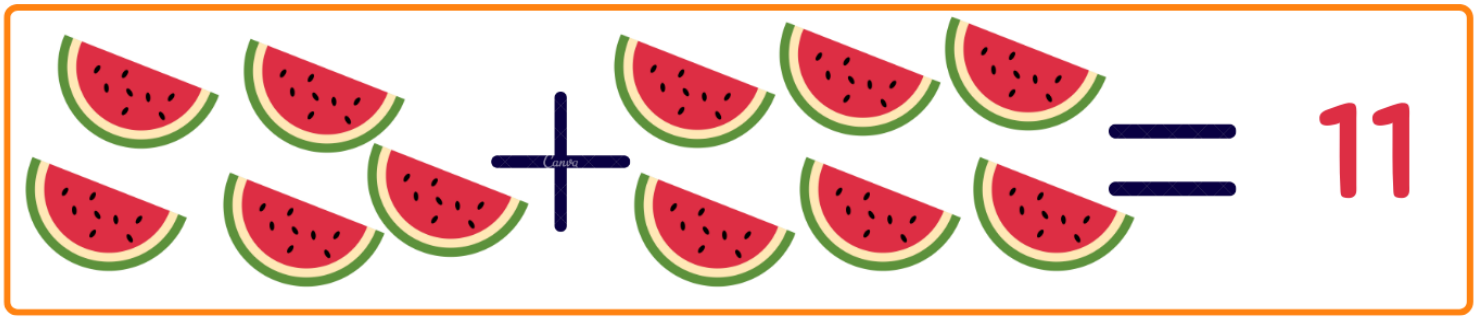

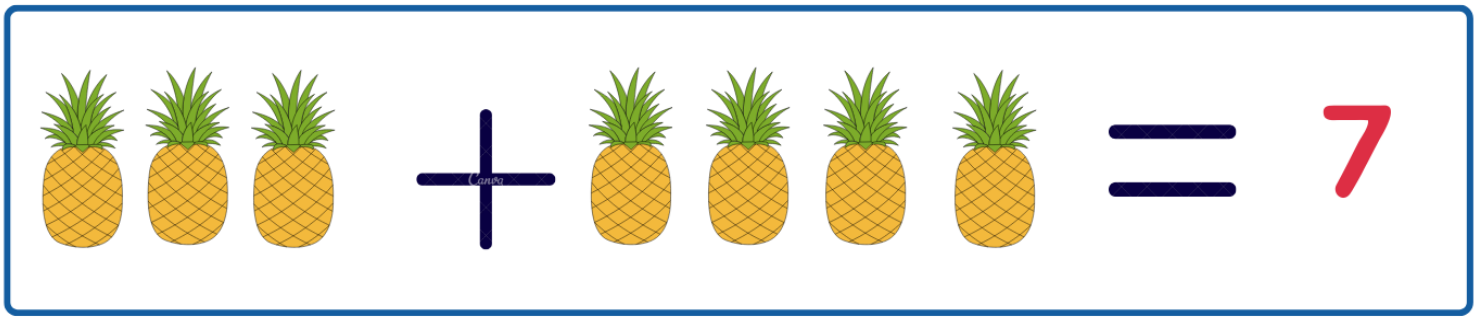

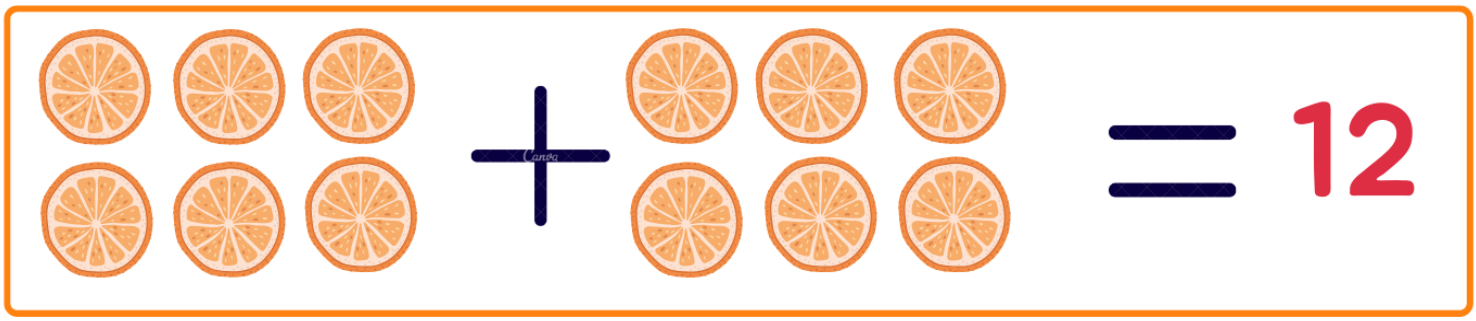

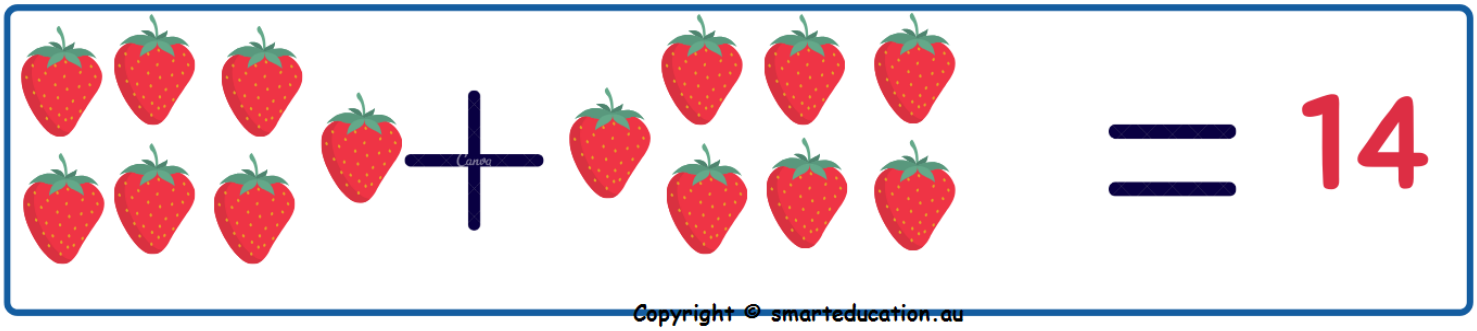

Add the objects in each box and write your answer after the equal sign.

Copyright © smarteducation.au